Nelson St Philip's C of E Primary School

We love to learn. We learn to love. We love and learn together

Class Barley

Remote learning

Friday 5th February 2021

Daily Lesson Timetable	Time (approximately)
Worship and Superstar assembly	15 minutes
Phonics	20 minutes
English	45 minutes
Fluent in 5	10 minutes
Maths	45 minutes
Daily PE challenge	5-10 minutes
Fun Time Friday	Afternoon activities

Worship:

Today, we are going to say a prayer or dua for Sir Captain Tom Moore and his family. Read the slides below to find out all about why he was so special.

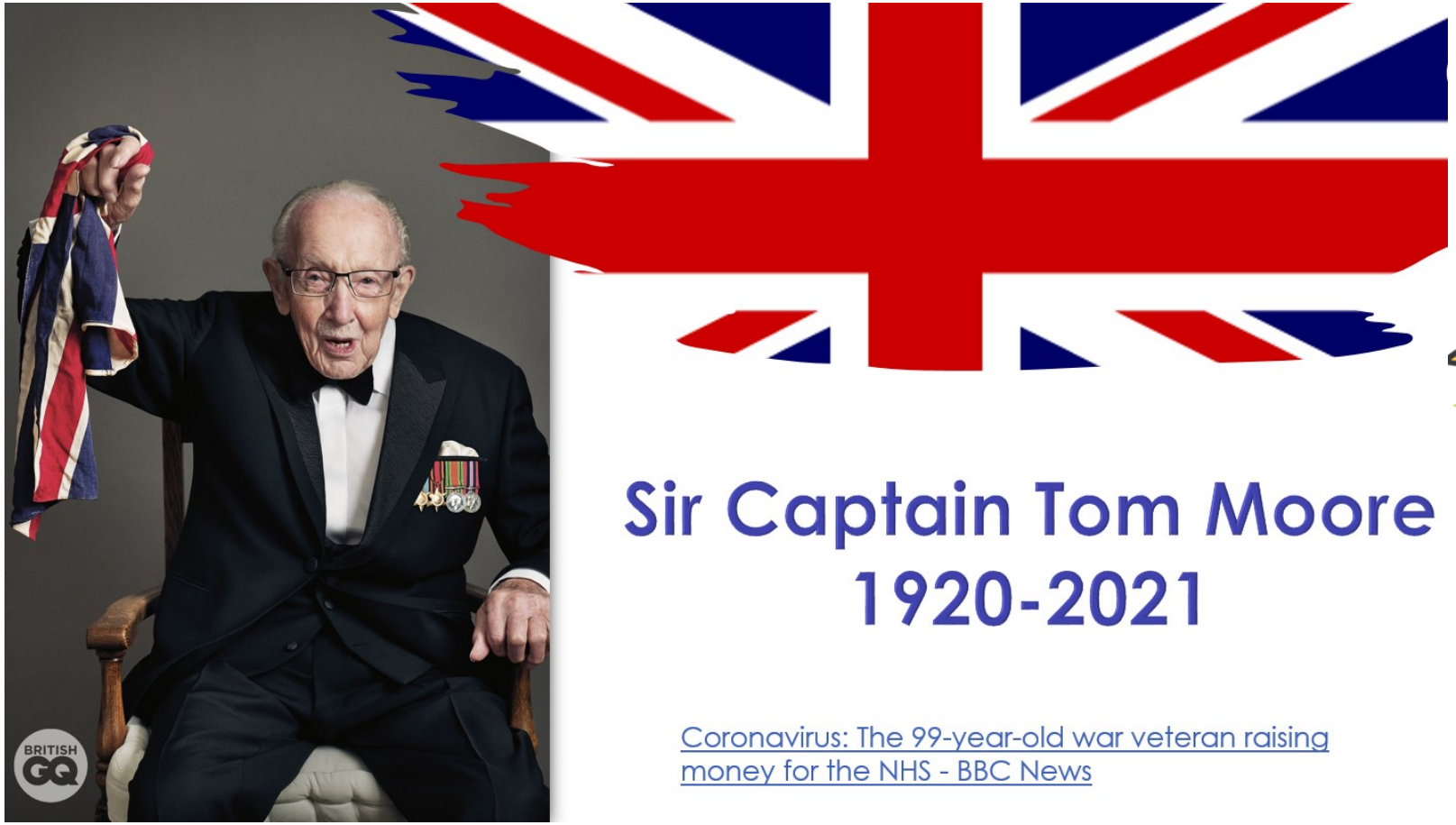

Click on the superstar image to visit our weekly superstar assembly

Coronavirus: The 99-year-old war veteran raising money for the NHS - BBC News

Worship:

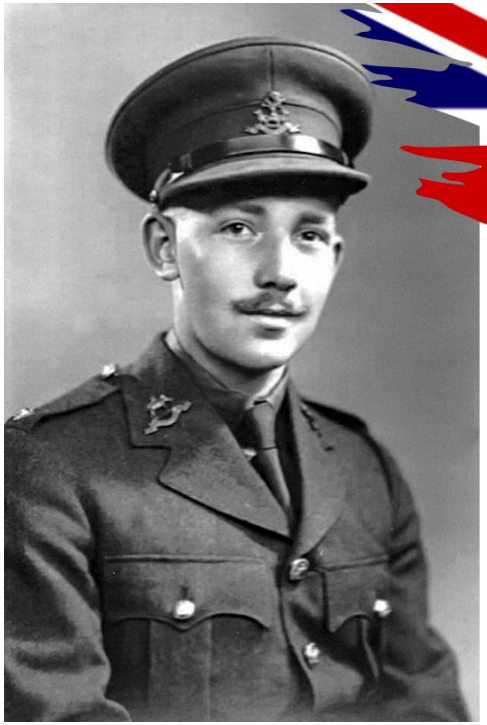

Captain Thomas Moore
(born 30 April 1920),

Captain Tom, was a former British soldier who served in India and in the Burma campaign during the Second World War.

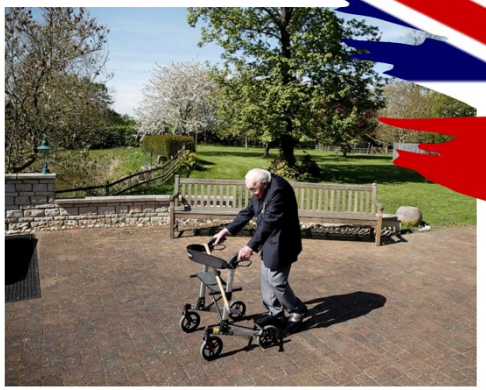

JustGiving™

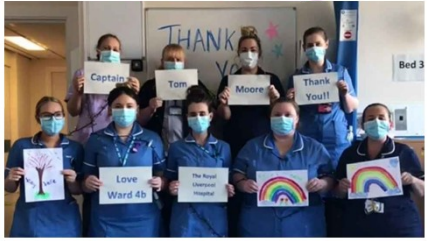

On 6 April 2020, at the age of 99, he began a walk around his garden in aid of NHS Charities Together during the COVID-19 pandemic.

He initially set a target of raising £1,000 by his hundredth birthday by doing 100 laps of his garden.

Worship:

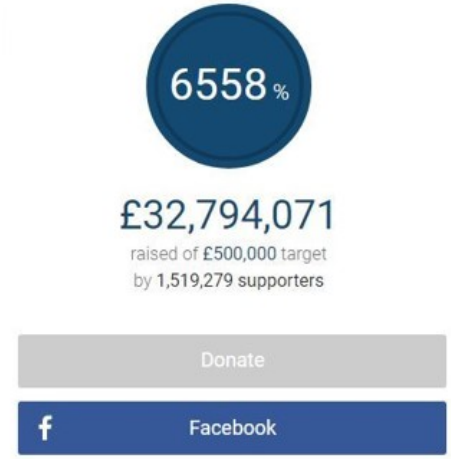

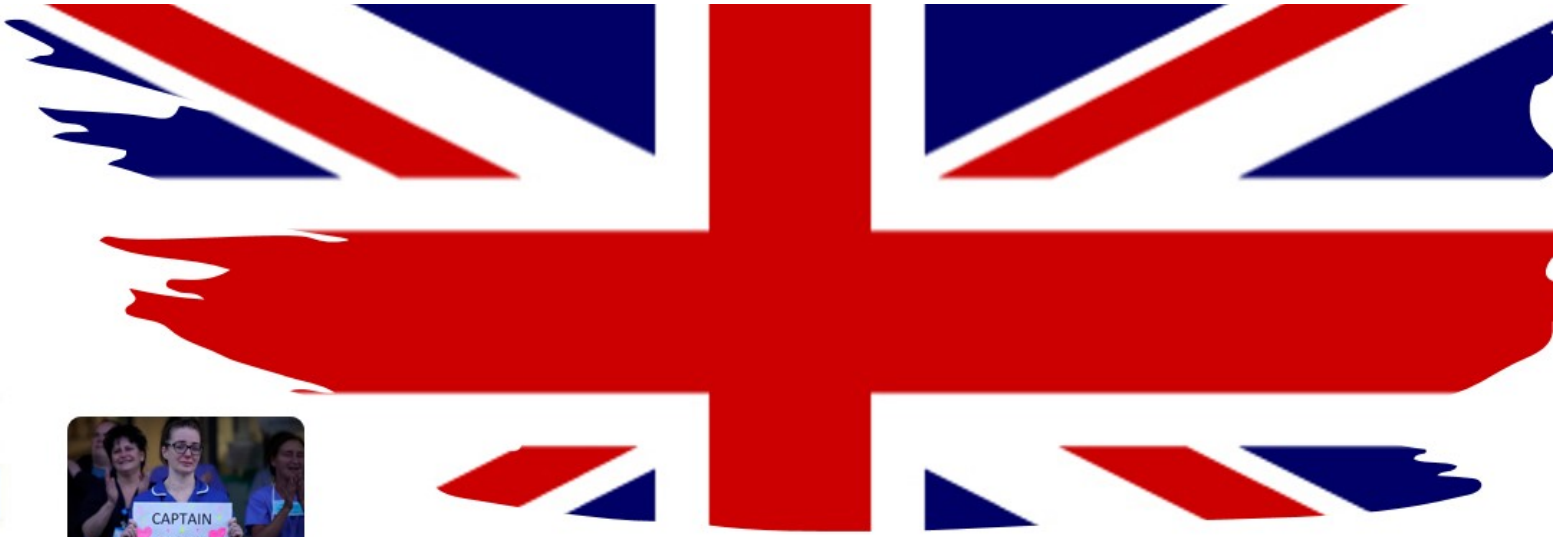

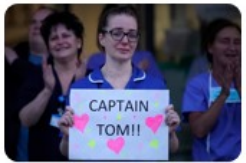

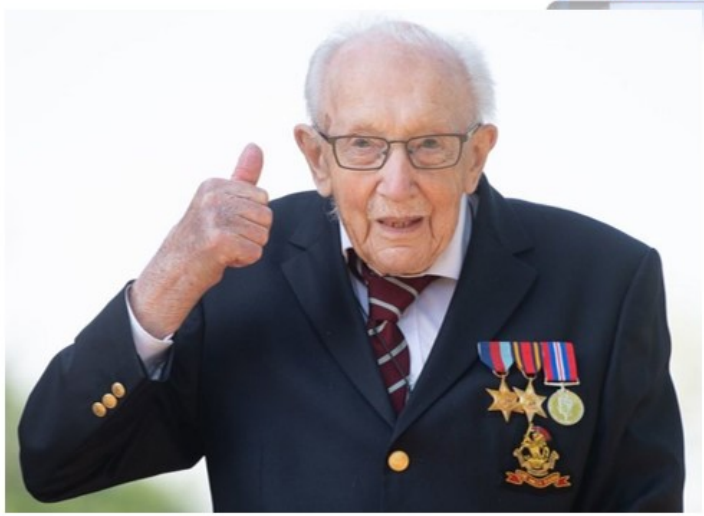

Within 24 hours, as soon as the public got wind of what he was doing, he smashed that target and his family set a new target.

After seven or eight days, he raised £100,000 and then shot up to £500,000 as more people around the world got involved as his videos went viral.

The final figure raised was over £32 million pounds from people that had donated towards the NHS.

Worship:

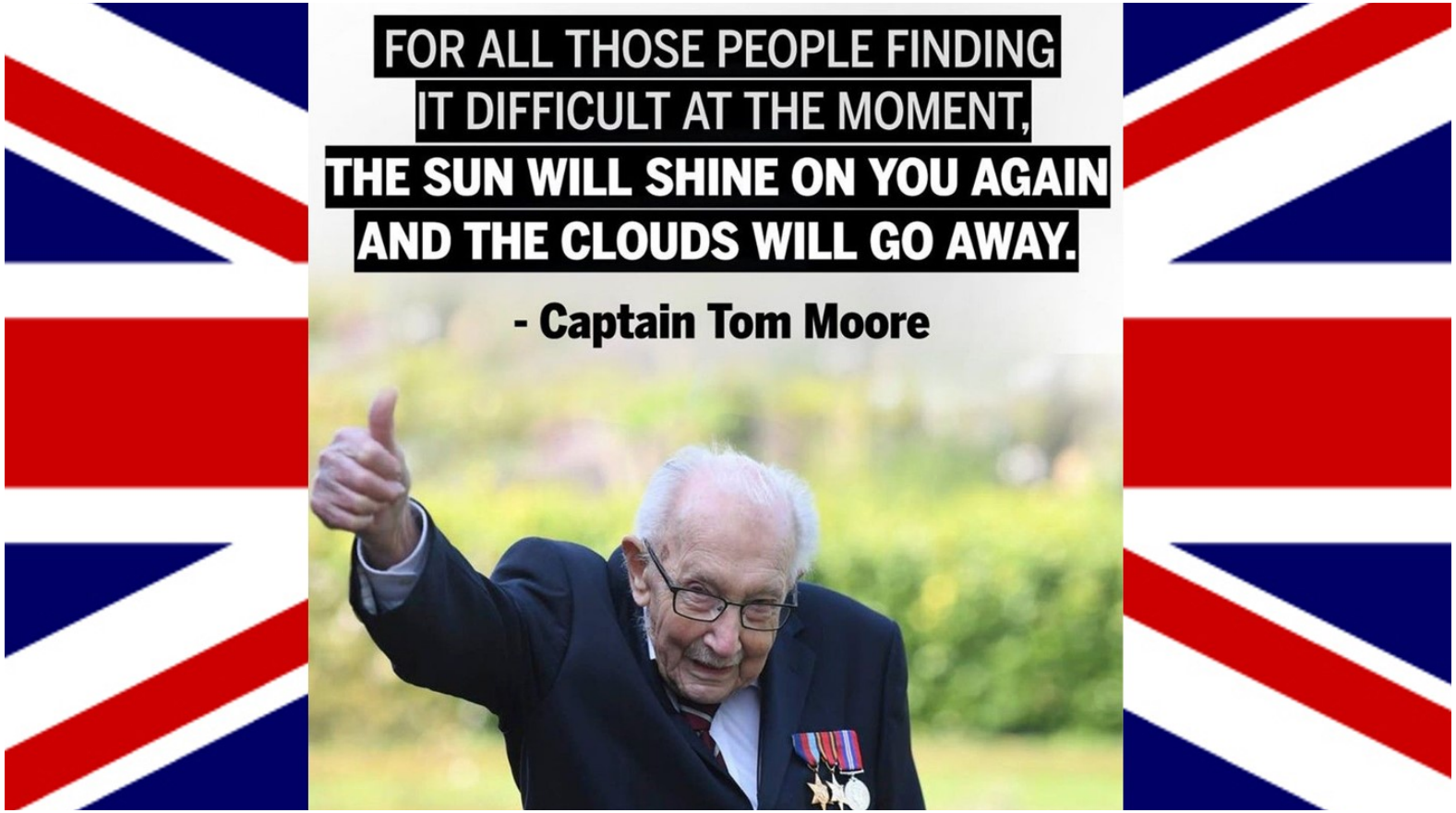

Dear Lord,

We pray for the families who have lost loved ones. May you give them peace and comfort during this difficult time. We thank you for your love and guidance, for the wonderful, courageous people like Captain Sir Tom Moore and the NHS staff who work tirelessly to protect us and keep our country safe.

Amen

Fun phonics Friday!

Interactive games

Today, you can explore the online games to practise all the phonics sounds that you have been learning this week. Click on the images to take you to the web links.

Dragon's Den

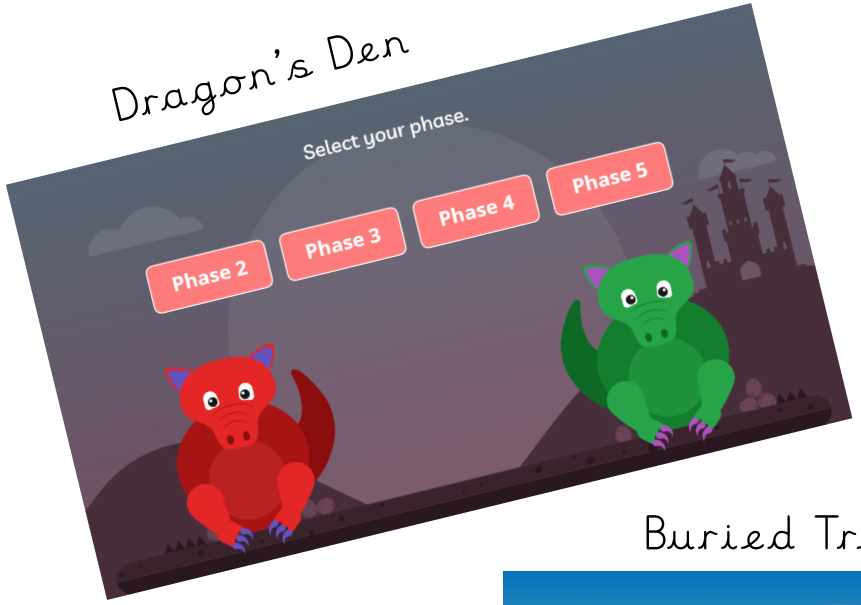

Sort all the different /a/ words. Click 'word sort'

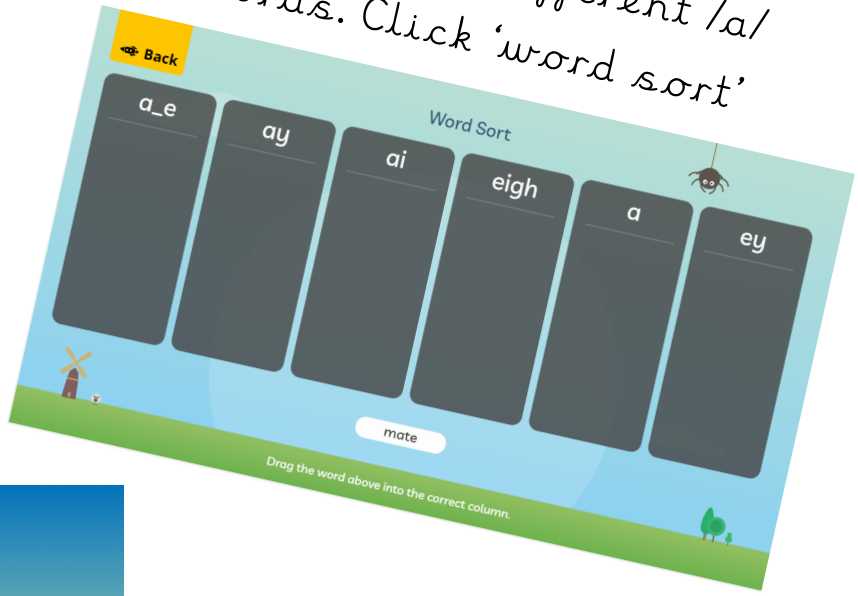

Buried Treasure

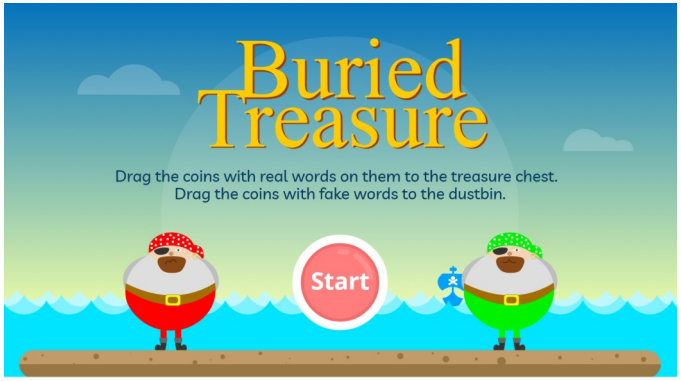

English LO: To answer key questions about a text

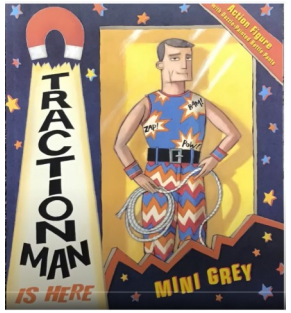

Listen to the next part of Traction Man today. Stop the video at 4 minutes 26 seconds. **Click on the image or link to access.** Now answer the questions below and complete the activity on the next slide.

Traction Man rescues the dolls. He says, "All in a day's work."

What do you think he means?

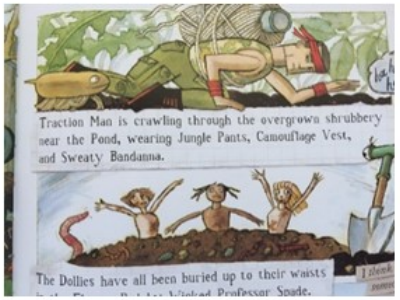

I think he means … because …

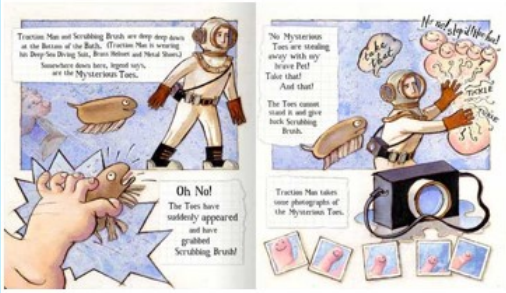

How does Traction Man show how he feels about his pet?

Traction Man shows how he feels …

English: Answer the questions in full sentences

Q. Do you think Traction Man like his green romper suit? Why?

Q. What words would you use to describe Granny?

Q. What is a bonnet?

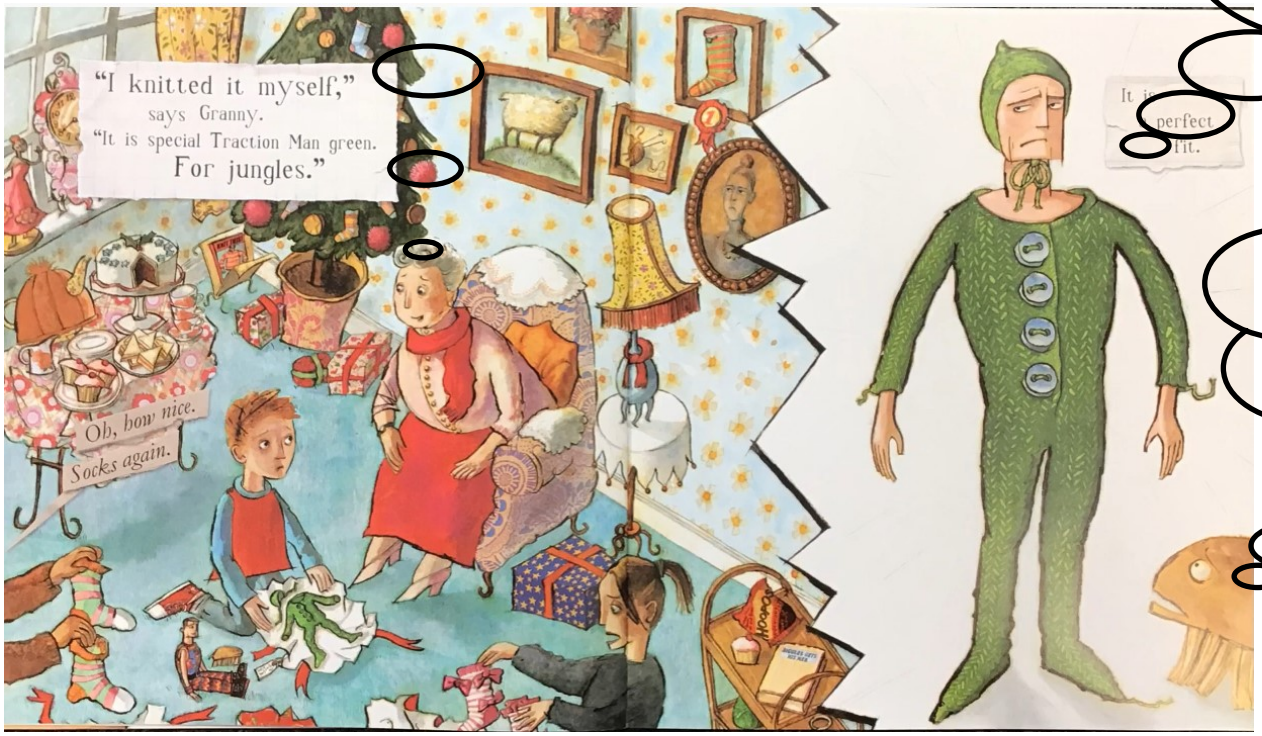

Write a thought bubble for each of the characters in the illustration.

THIRD SPACE LEARNING

Year 1
Week 17 – Day 5

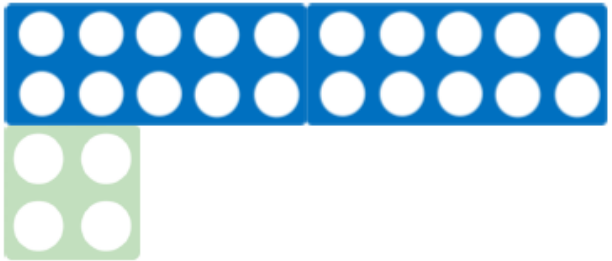

A. 4 + ? = 20

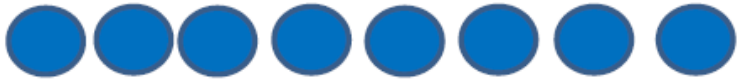

B. Half of 8 = ?

C. 22 - 13 = ?

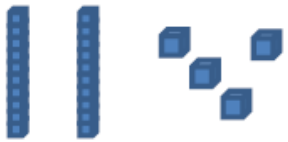

Use...

Base 10

...to help you

THIRD SPACE LEARNING

Year 1
Week 17 – Day 5 (answers)

A. 4 + 16 = 20

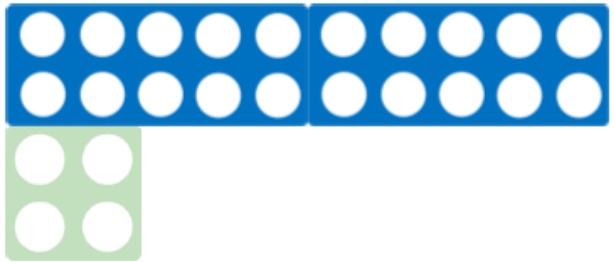

B. Half of 8 = 4

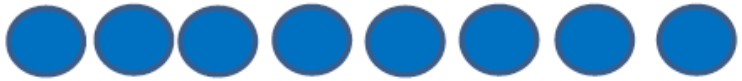

C. 22 - 13 = 9

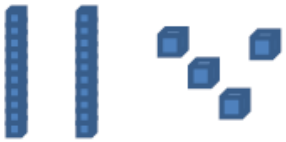

Use...

Base 10

...to help you

THIRD SPACE LEARNING

Year 2
Week 17 – Day 5

A. 50 + 22 =

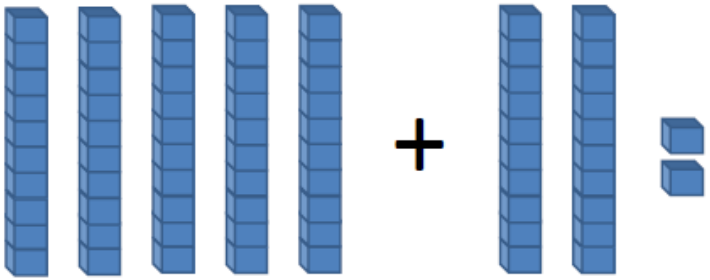

B. $\frac{3}{4}$ of 20 =

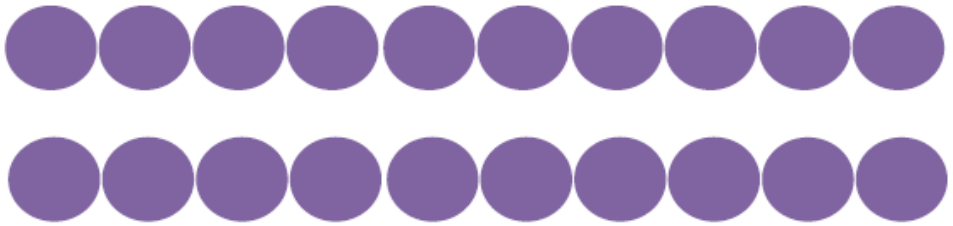

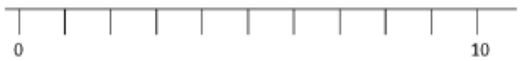

C. 22 + 39 =

Use...

A number line

...to help you

THIRD SPACE LEARNING

Year 2
Week 17 – Day 5 (Answers)

A. 50 + 22 = 72

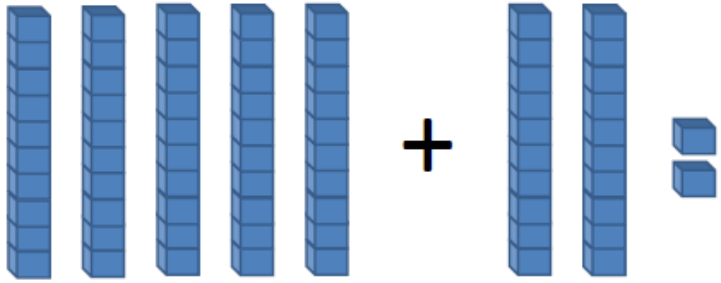

B. $\frac{3}{4}$ of 20 = 15

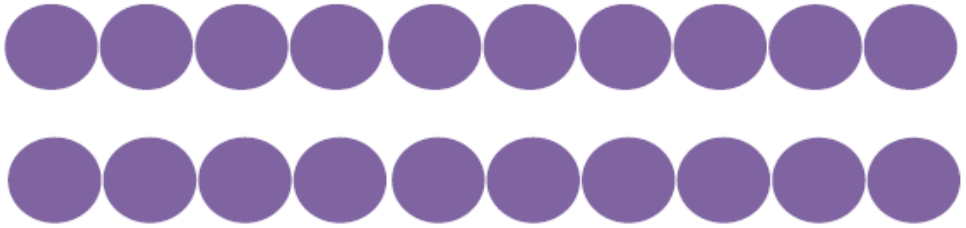

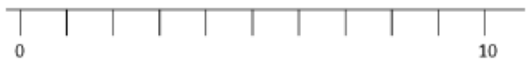

C. 22 + 39 = 61

Use…

A number line

…to help you

Maths LO: To use "more than", "less than" and "equal to" to compare objects to 50

Year 1 Lesson : Place value

Join Miss Peel for today's maths tutorial by clicking the link below. If you do not have access to this, please download the PowerPoint **on the remote learning page** then complete the activities over the next 2 slides.

https://www.loom.com/share/c73e5403e10149488f8bbebbb95500b9

Maths LO: To use "more than", "less than" and "equal to" to compare objects to 50

Year 1: Task 1

Match the words and symbols.

is more than	>
is less than	=
is equal to	<

Use symbols to compare.

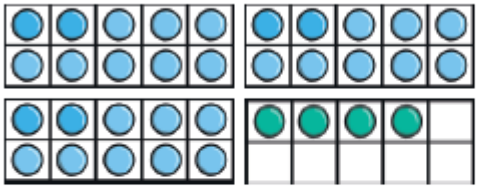		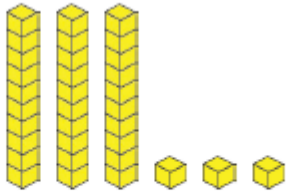
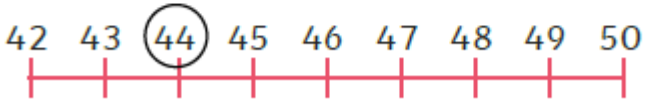		4 tens and 4 ones
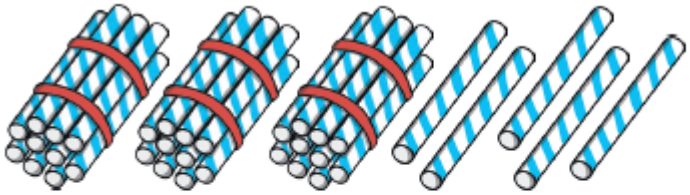		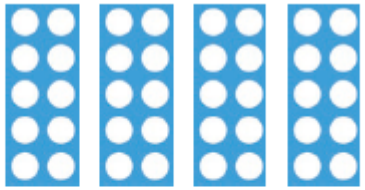
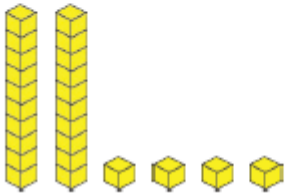		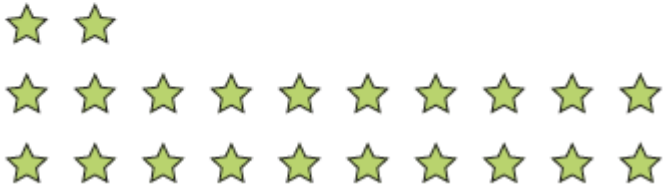

Maths LO: To use "more than", "less than" and "equal to" to compare objects to 50

Year 1: Task 2

Put the correct symbol in the box to compare the numbers:

10		12
16		10
4+1		41
15+5		16
5+5		10
13+10		23
16+4		22

Challenge!

Circle all the numbers from the track that **cannot** go in the box. Explain why.

6 < ☐

1	2	3	4	5	6	7	8	9

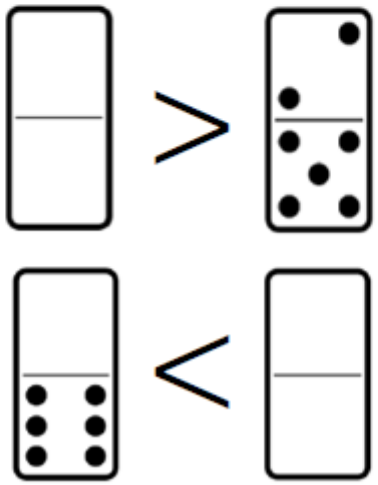

Complete the blank dominoes.

Maths

LO: To use "more than", "less than" and "equal to" to compare objects to 100

Year 2

Join Miss Peel for today's maths tutorial by clicking the link below. If you do not have access to this, please download the PowerPoint **on the remote learning page** then complete the activities over the next 2 slides.

https://www.loom.com/share/c73e5403e10149488f8bbebbb95500b9

Maths LO: To use "more than", "less than" and "equal to" to compare objects to 100

Year 2

Activity 1:

Lola and Freddie have represented numbers with tens and ones, or base 10.
Who do you agree with? Why?

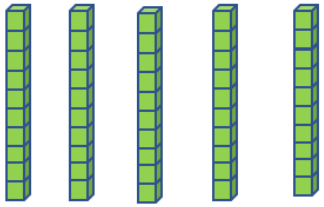

My number is greater because it is worth 50. Freddie's is worth 44.

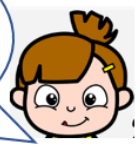

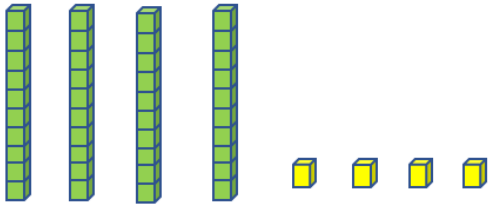

My number must be greater, because I used more tens and ones altogether.

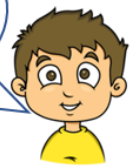

Activity 2:

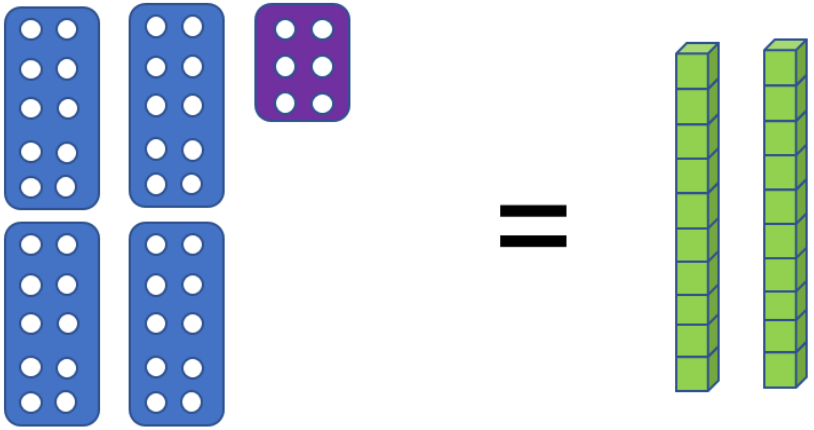

Can you add some more base 10 to make the number tiles and the base 10 equal?
How much did you need to add to make them match?

Maths LO: I use addition and subtraction skills to solve a 2 step problem (money)

Year 2 Activity 3

Put the correct symbol in the box.

12		35
43		47
3+6		10
20+8		25
46		30+16
88		70+17
22+3		20+1

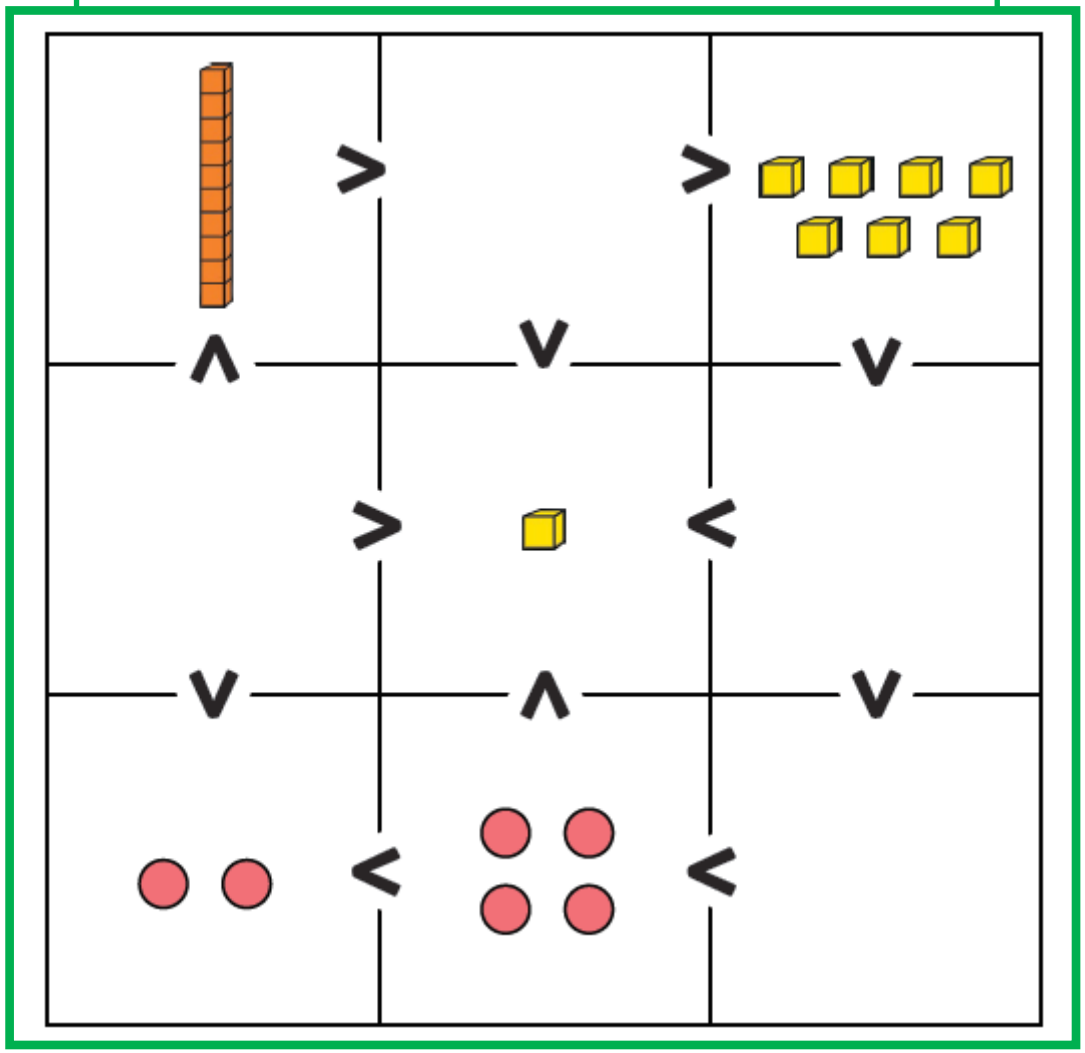

Challenge! This is a comparison puzzle. You have to put numbers in the blank boxes. Look carefully at the symbols. Can you solve it?

Maths (additional activities)

Log in to your TTRockStar account and practise your timetables! Your Username and Password were given out in the front of your home learning book.

Click here to access TTRS

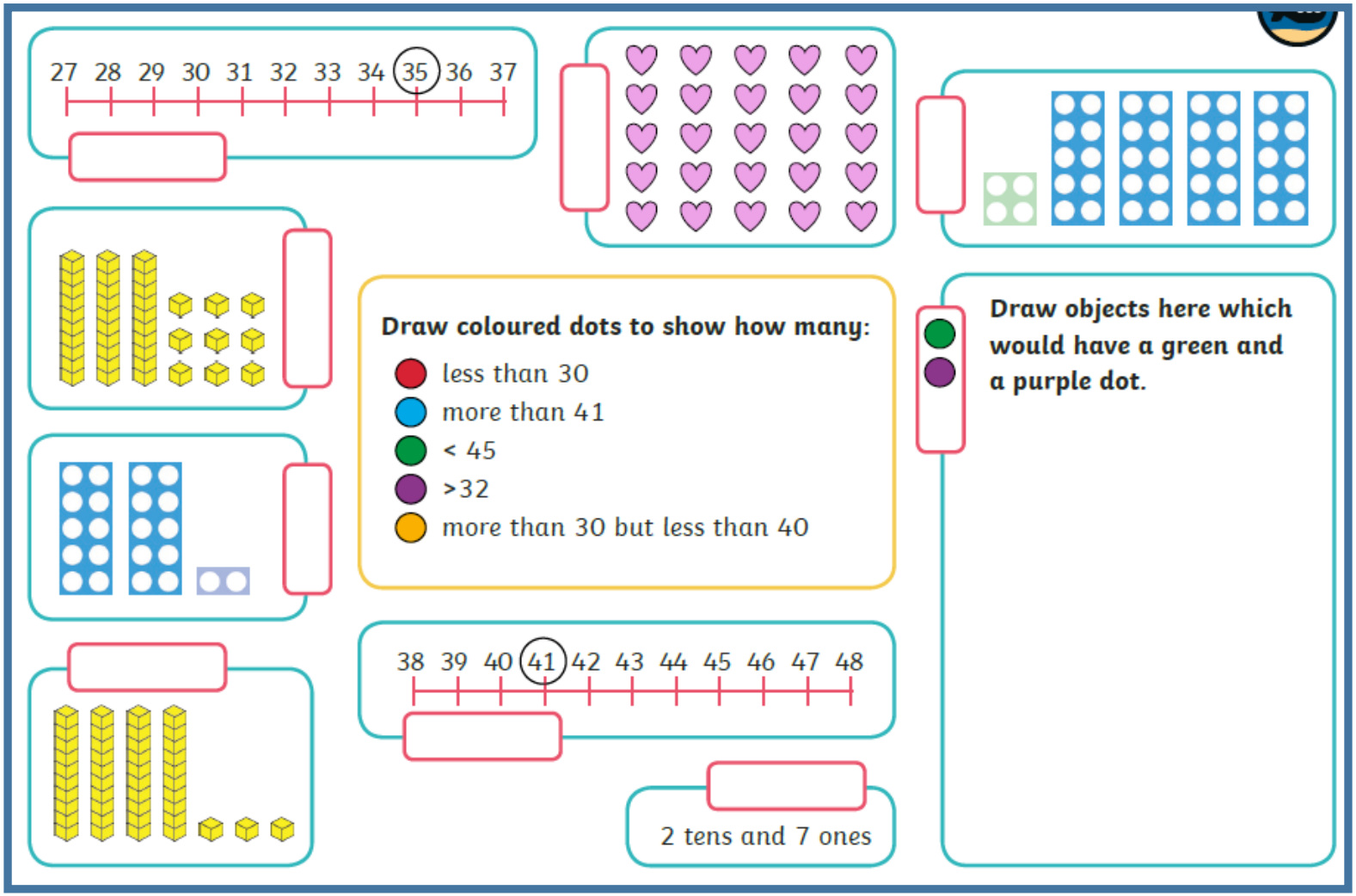

Compare the representations below.

Daily PE challenge

Come and exercise with a challenge session delivered by Mr Ashworth!

Click on the tennis ball to access the video link for today's challenge.

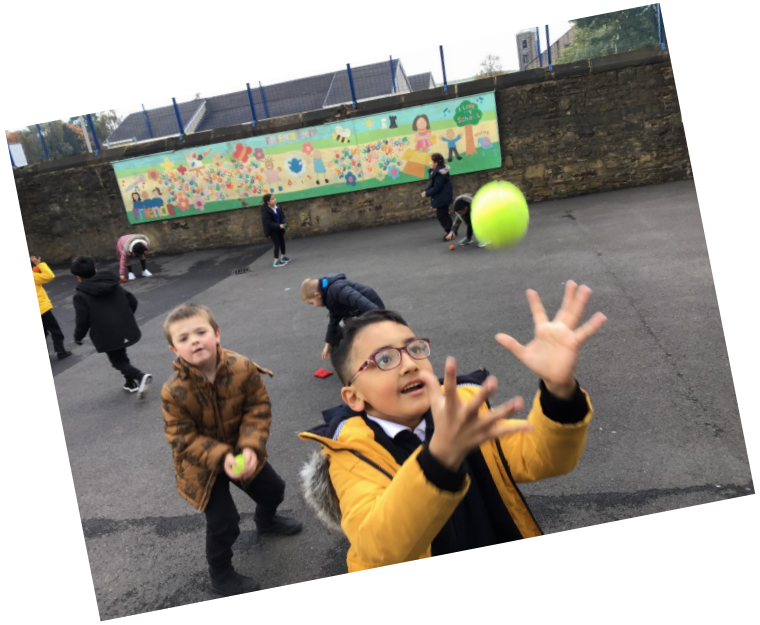

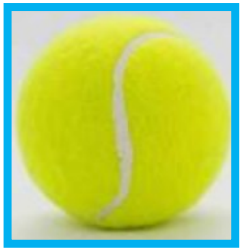

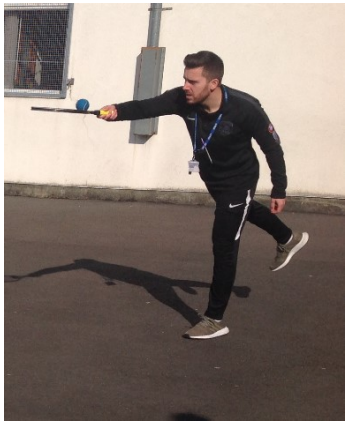

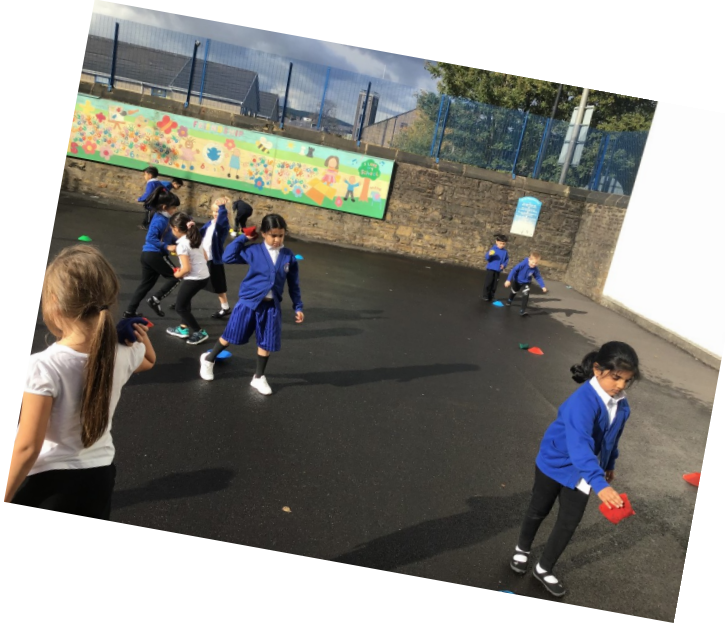

Fun Time Friday

On Friday afternoons, we would like you to make sure that you have a break from the computer, laptop or any other screen. We want you to take part in fun tasks, which will offer a much needed and well-deserved break from your hard work with online learning.

Have look at some fun activities that you can do this week.

As a family, design outfits that express who you are individually!	Put on your favourite music and sing your favourite song!	Talk to someone at home about how you're feeling.	Spend time doing something that makes you happy!	Draw/paint your emotions – what colour are the different emotions to you?
Spend time with your family – play games, go for a walk or do something creative together.	**Children's Mental Health Week – Express Yourself**			Draw a picture of yourself and write on it the things that you like about yourself!
	Spend time doing something that helps make you calm.	Dress up in your favourite outfit!	Create (draw or build) a place you'd like to visit!	

Fun Time Friday

Have look at some fun activities that you can do this week.

Fitness challenge

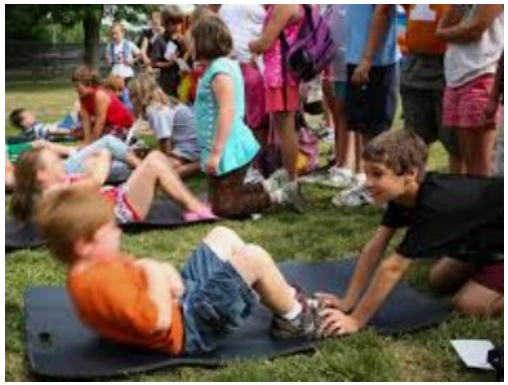

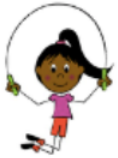

Challenge someone in your house or someone else you can contact to a fitness battle. See who can do the most sit ups or push ups in one minute, or come up with your own ideas.

30 Random Acts of Fun

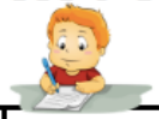

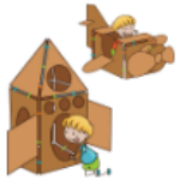

Make an outdoor obstacle course	Make an indoor Scavenger Hunt	Create a game using food cartons, boxes, and containers	Practice dribbling a ball with each hand for 5 minutes	Surprise your parents by vacuuming the rugs	Ride your bike for 20 minutes	Juggle an inflated freezer bag or soccer ball
Build a fort with couch cushions and pillows	Make up a dance and teach it to a parent or sibling	Write letters to friends or relatives	Dribble a soccer ball through obstacles	Toss a stuffed animal in the air and catch it 50 times	How many stacked pillows can you jump over?	Design and create your own jump rope
Make a game with a laundry basket and rolled up socks	Design a workout with at least 4 exercises	How high can you build a tower with playing cards?	Practice throwing and rolling a ball at several cans lined up	Make a sculpture with recyclables	Play your favorite music and DANCE!	Pick out a game for family game night
Practice your standing long jump and measure your distance	Jog and/or walk around your home for at least 10 minutes	Weed the flower beds and garden	Play catch with a sibling or parent for 10 minutes	Design an obstacle course in your house or backyard	Jump rope for at least 5 minutes	Hold a plank and count by 5's to 200, 2's to 100
Write a letter to a teacher	Make a bowling alley with home-made pins	1. Each day choose at least one activity to complete. 2. After completing each activity, color in the square. 3. If you want to repeat an activity already completed, great! Enjoy what you love. 4. How many activities can you complete throughout the next 30 days? 5. Take a picture of your completed challenge and share with your friends or teachers.				

Fun Time Friday

Mindfulness colouring

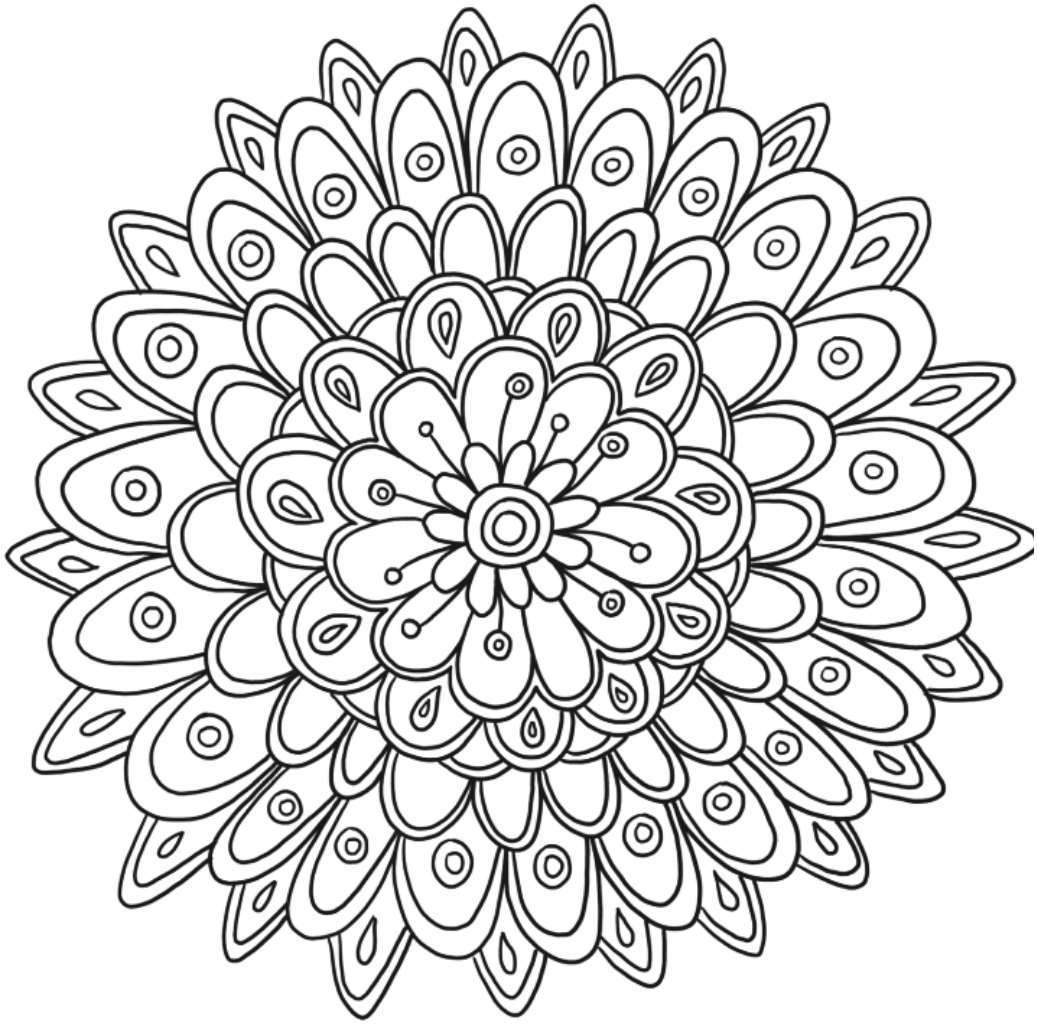

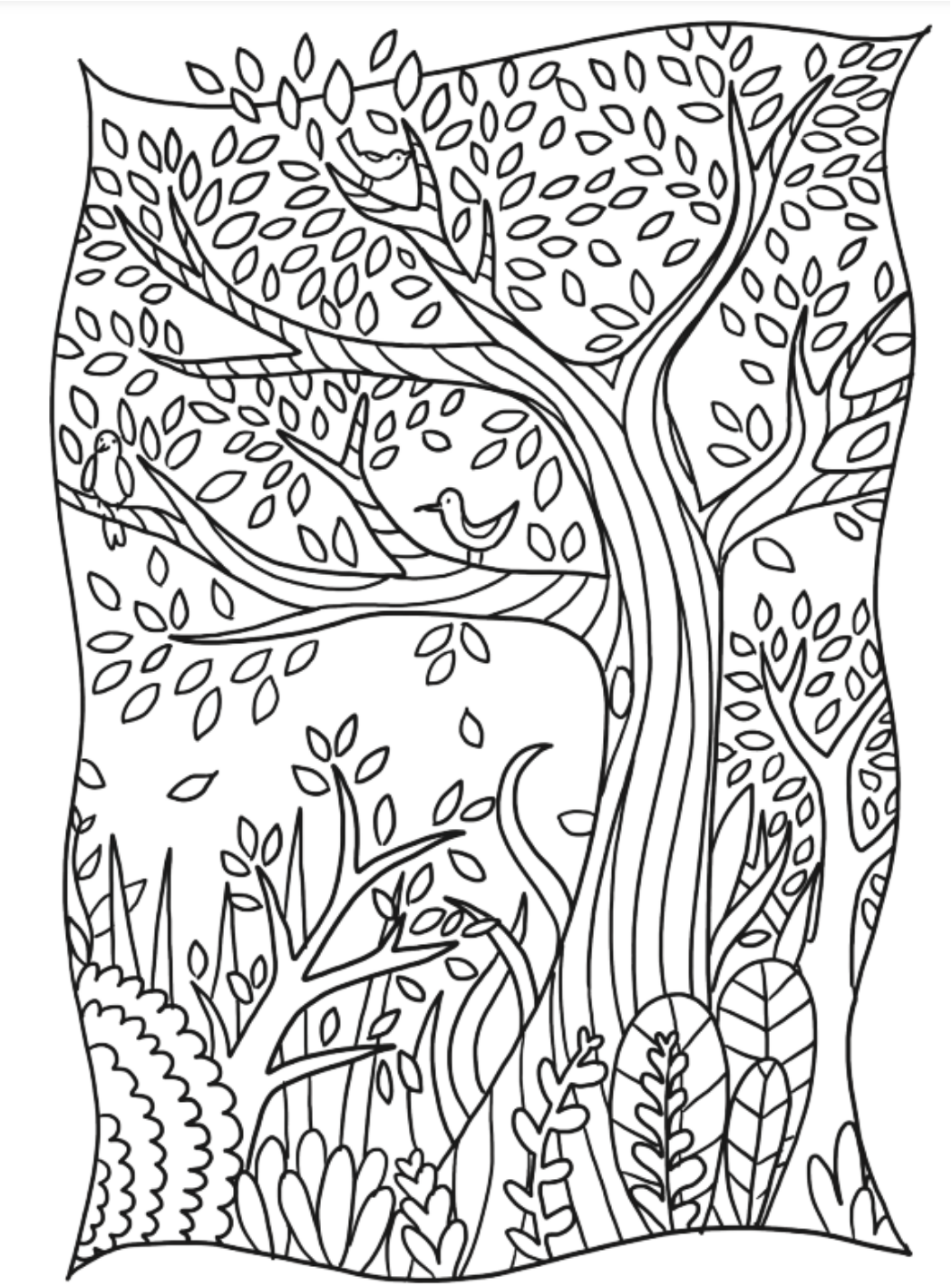