THIRD SPACE LEARNING

Ready-to-go Lesson Slides
Year 1

Time
Lesson 3

To tell the time to the hour

- ❑ I know that the short hand on a clock is the hour hand
- ❑ I know that the long hand on a clock is the minute hand

Starter:

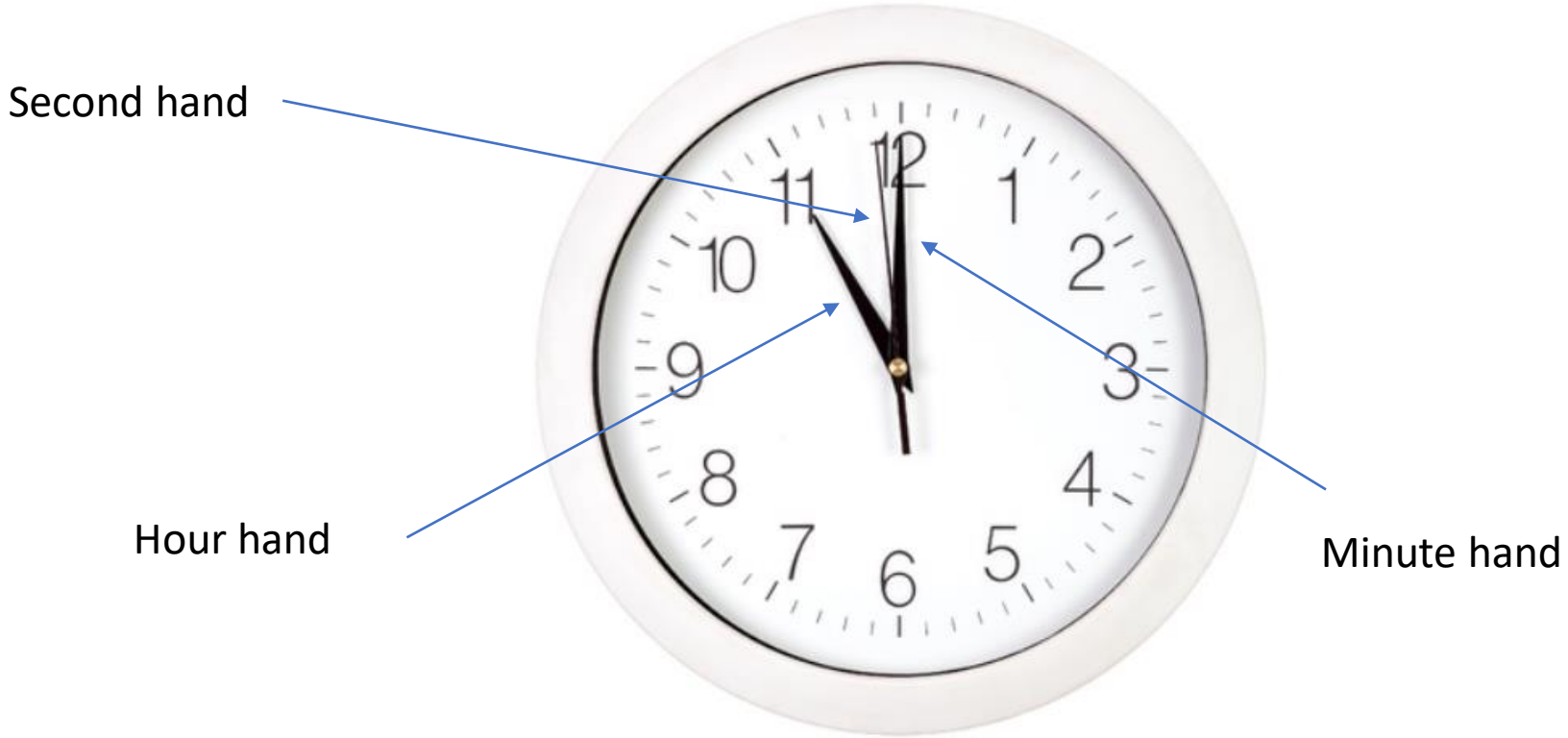

To tell the time to the hour

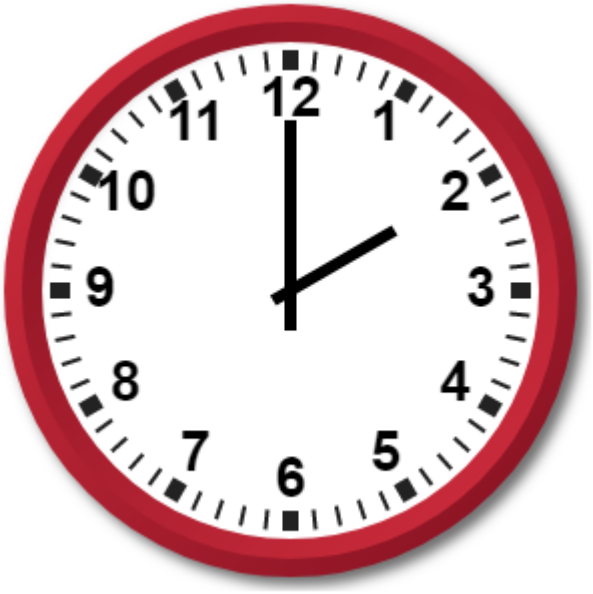

Talking time:

What time is the clock showing?

To tell the time to the hour

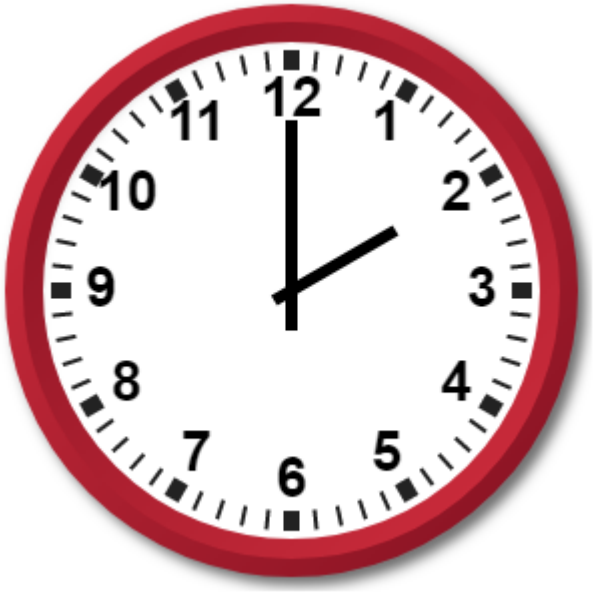

Talking time:

What time is the clock showing?

2 o’clock

To tell the time to the hour

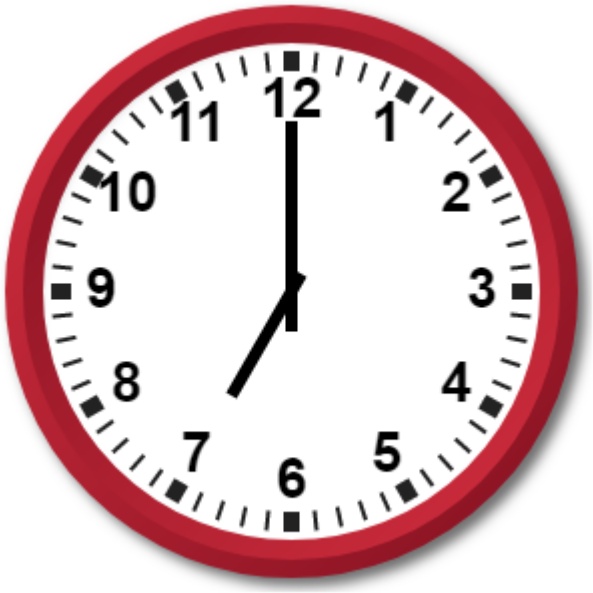

Talking time:

What time is the clock showing?

To tell the time to the hour

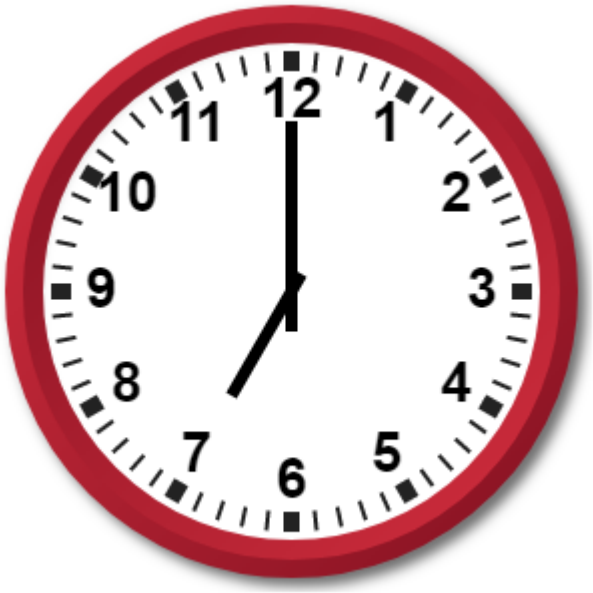

Talking time:

What time is the clock showing?

7 o’clock

To tell the time to the hour

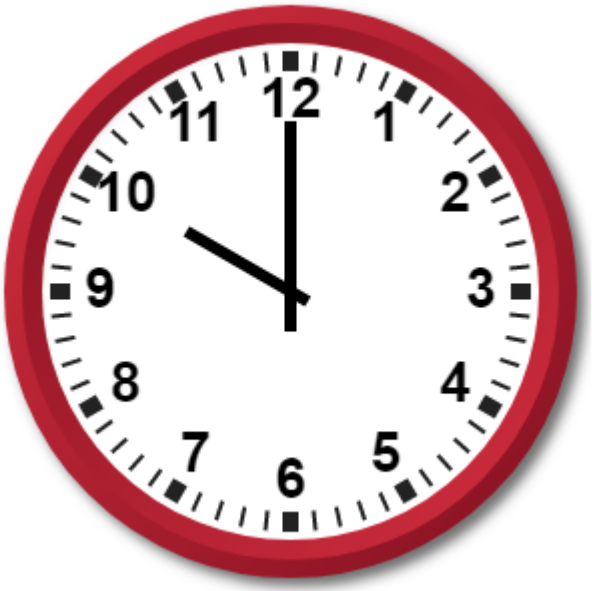

Talking time:

What time is the clock showing?

To tell the time to the hour

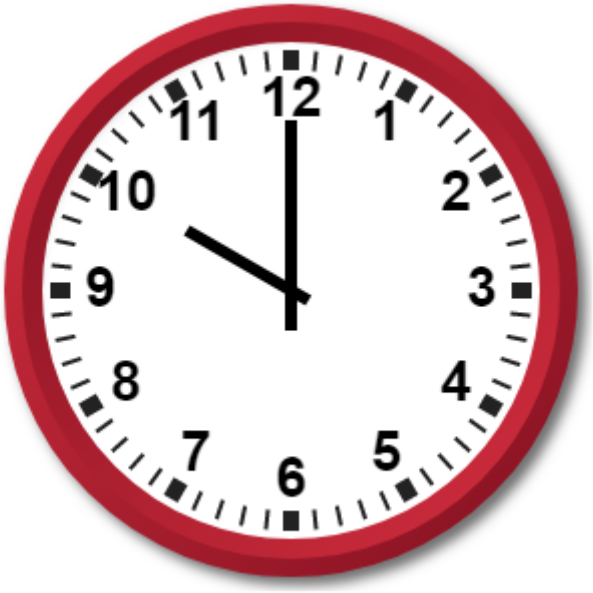

Talking time:

What time is the clock showing?

ten o’clock

To tell the time to the hour

Match the clocks to the correct time.

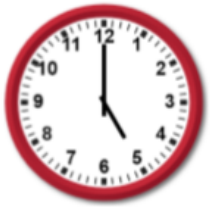

Eight o'clock

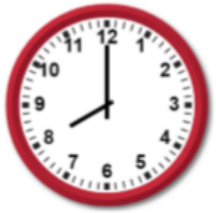

Eleven o'clock

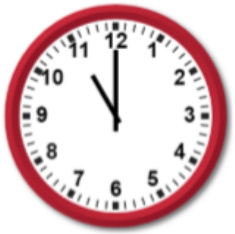

5 o'clock

Extension:
Can you draw or make some other times on your own clock?

To tell the time to the hour

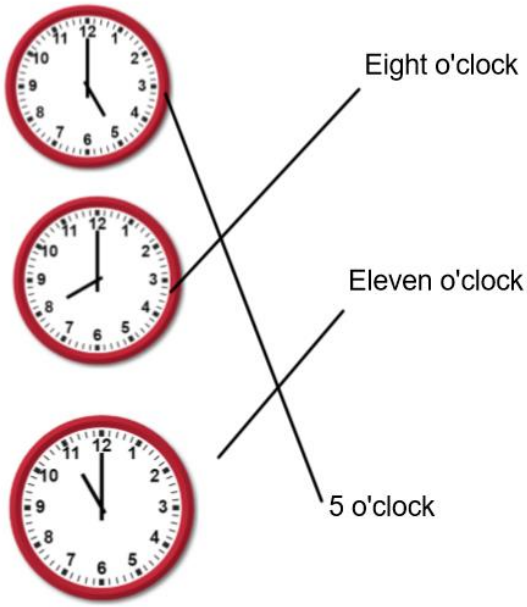

Match the clocks to the correct time.

Extension:
Can you draw or make some other times on your own clock?

To tell the time to the hour

Talking time:

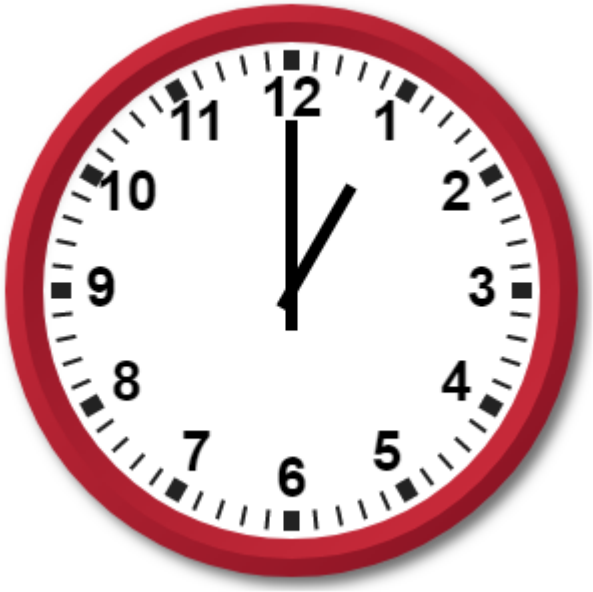

Finish the sentence.

The time is ___ o’clock.

To tell the time to the hour

Talking time:

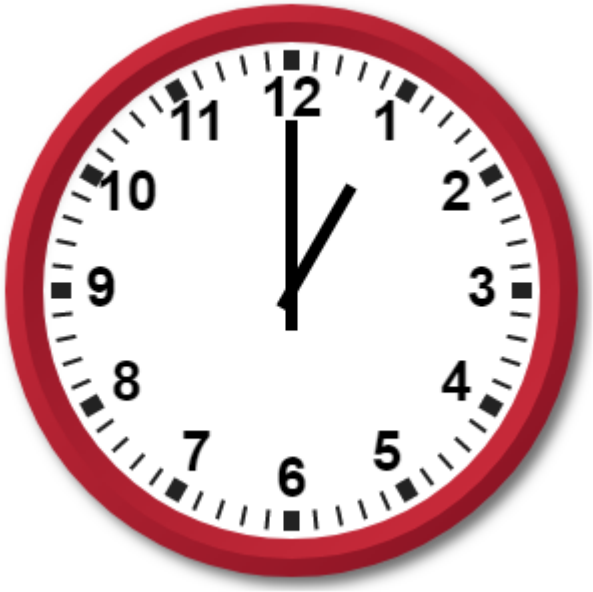

Finish the sentence.

The time is one o’clock.

To tell the time to the hour

Talking time:

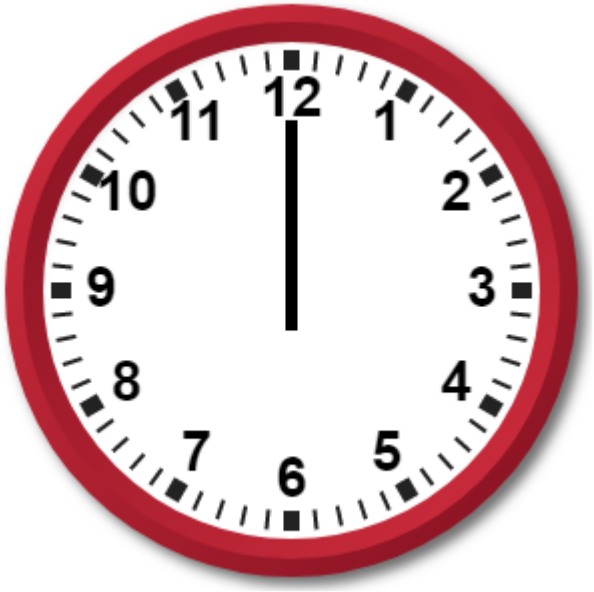

Finish the sentence.

The time is ___ o’clock.

To tell the time to the hour

Talking time:

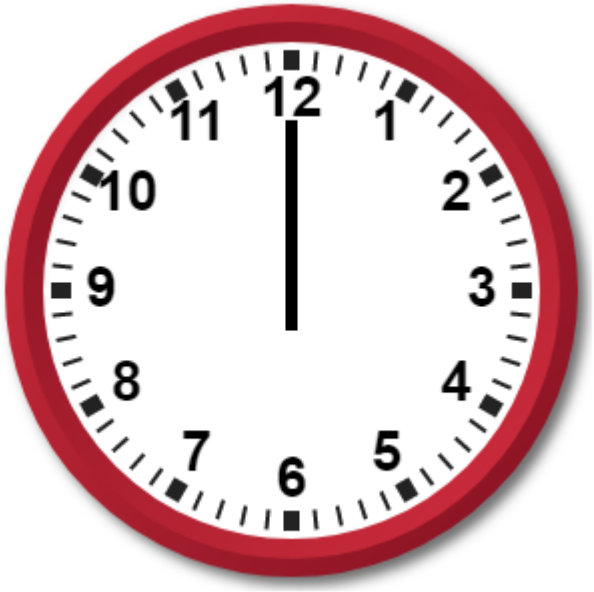

Finish the sentence.

The time is twelve o’clock.

To tell the time to the hour

- ❑ I know that the short hand on a clock is the hour hand
- ❑ I know that the long hand on a clock is the minute hand

Evaluation:

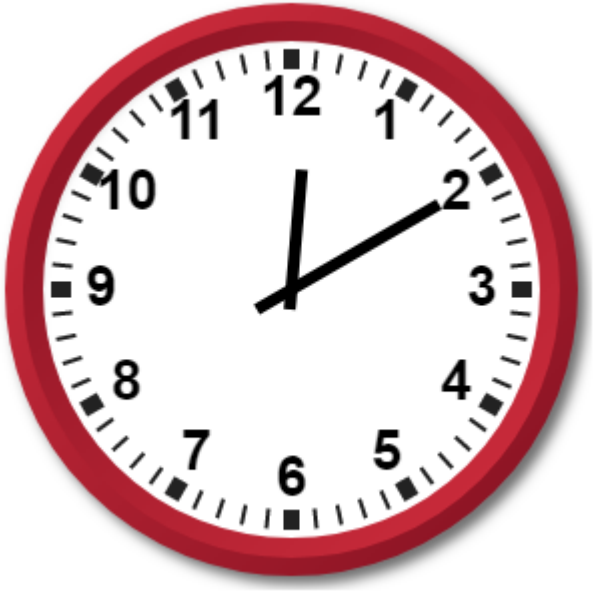

Dele thinks the time is 2 o'clock. He is incorrect. What mistake has he made?

To tell the time to the hour

- ❑ I know that the short hand on a clock is the hour hand
- ❑ I know that the long hand on a clock is the minute hand

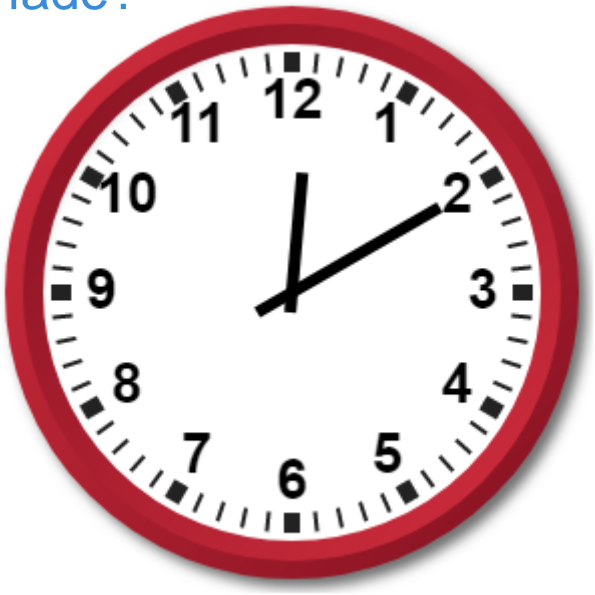

Evaluation:

Dele thinks the time is 2 o'clock. He is incorrect. What mistake has he made?

Dele is incorrect because he has mixed up the hands. At 2 o'clock the long hand should be on the 12 and the short hand should be on the 2, not the other way around.

Varied Fluency

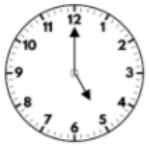

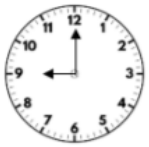

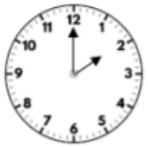

- Match the times to the clocks.

9 o'clock

Two o'clock

5 o'clock

- Complete the times.

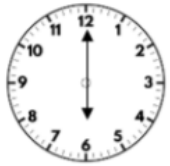

The time is ___ o'clock

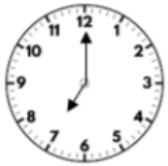

The time is ___ o'clock

Draw the hour hand and minute hand on clock faces to show the times:

Eight o'clock

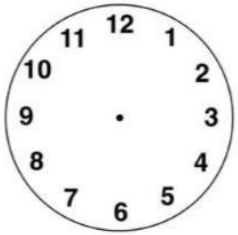

1 o'clock

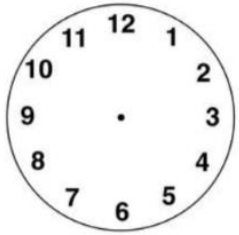

Twelve o'clock

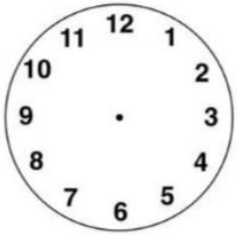