Nelson St Philip's C of E Primary School

We love to learn. We learn to love. We love and learn together

Class Pendle

Remote Learning

Tuesday 12th January 2021

Daily Lesson Timetable	Year 1 (approximately)	Reception (approximately)
Phonics	20 minutes	20 minutes
English	45 minutes	30 minutes
Maths	55 minutes	30 minutes
Computing	45 minutes	30 minutes
Reading time	30 minutes	15 minutes
Spelling	10 minutes	10 minutes
PE	30 minutes	30 minutes
Worship	15 minutes	15 minutes

Mrs Variyam's Phonics

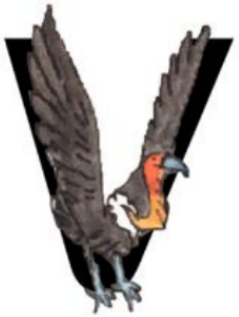

Todays sound is … v

Remember start on the line, down a wing, up a wing

Watch your lesson here

https://www.youtube.com/watch?v=Zsp2O_wTtNE

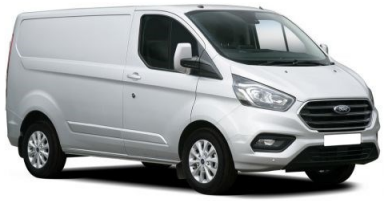

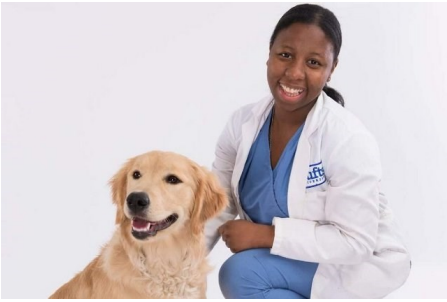

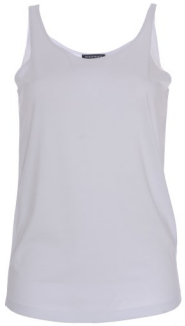

Can you write these words in your book?

Can you read these words?

vat

van

vet

Vic

Kevin

Miss Nuttall's Phonics

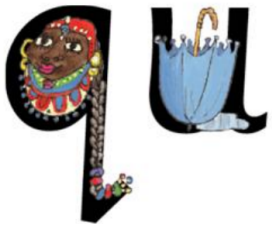

Todays sound is the diagraph… qu

Remember start on the line, round her head, past her earing and down her hair.

Watch your lesson here

https://www.youtube.com/watch?v=JXrqVxmaugQ

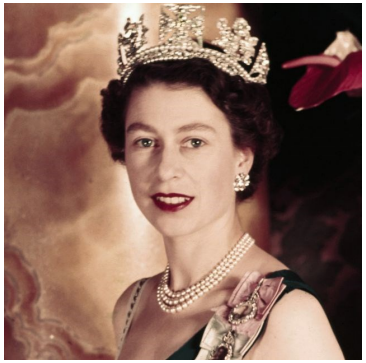

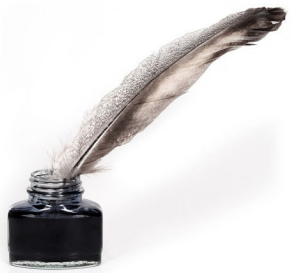

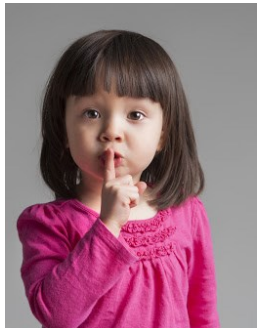

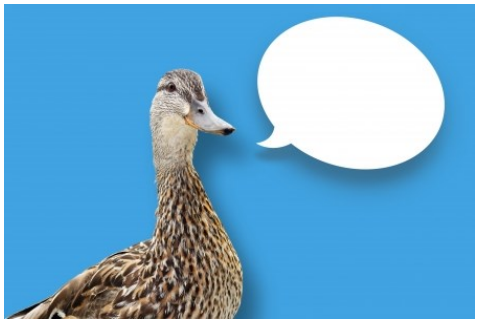

Can you write these words in your book?

Can you read these words?

quit

quiz

quack

quick

Mrs Hussain's Phonics

Todays sound is the digraph… ir

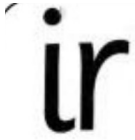

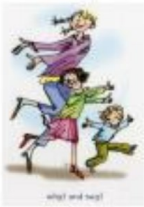

Whirl and twirl. IR!

Watch your lesson here

https://www.youtube.com/watch?v=V5j-oz3zefw

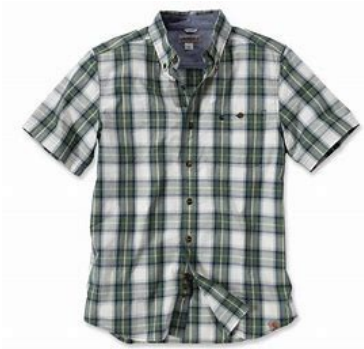

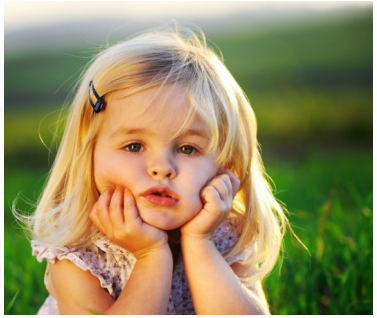

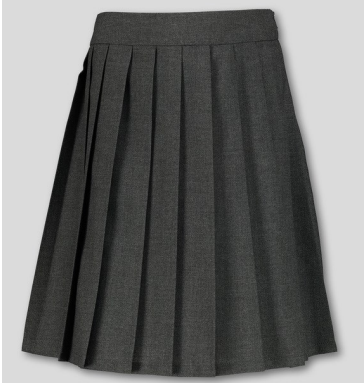

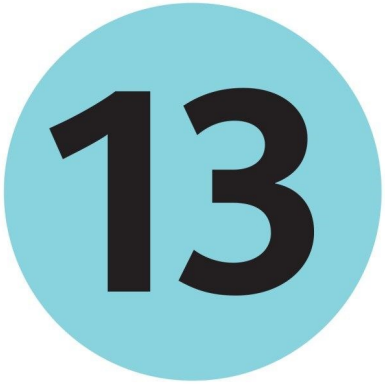

Can you write these words in your book

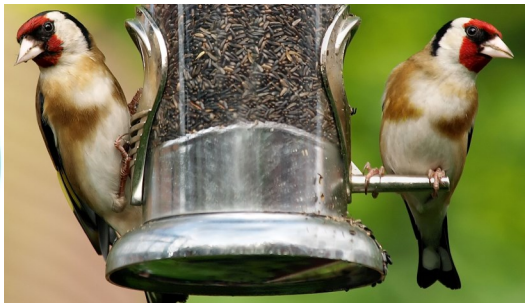

Can you read these words?

sir

dirt

first

stir

Extra Phonics

Remember you can always use games to practice your phonics

- Tricky word snap
- I spy
- Sound hunt

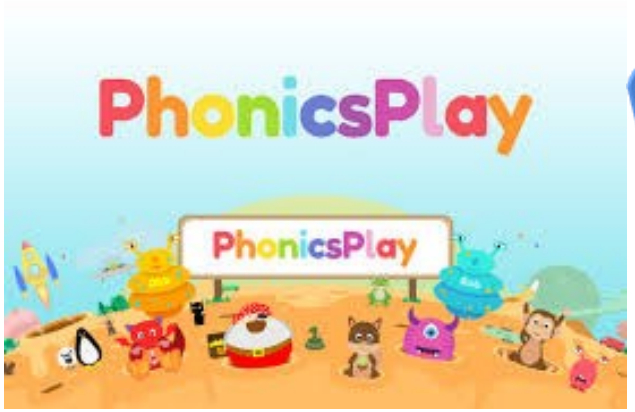

www.phonicsplay.co.uk

www.phonicsbloom.com

English LO: To identify and describe characters feelings.

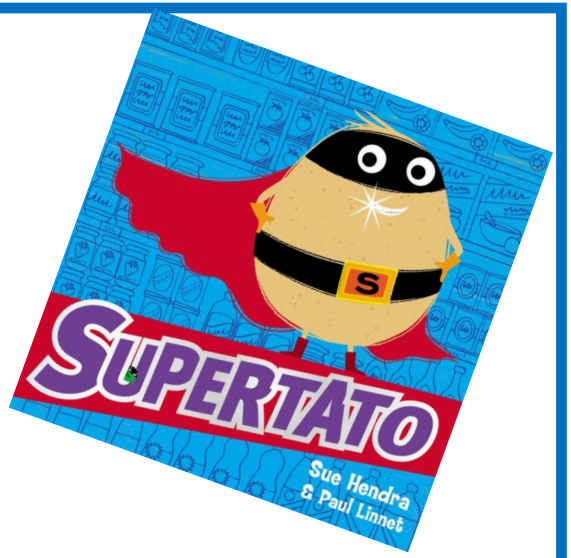

First read the last few pages of Supertato. (click on the cover).

Hooray! The Evil Pea has finally been stopped and is trapped inside the jelly.

Was your prediction correct?

In stories character can feel lots of emotions, just like we do in real life.

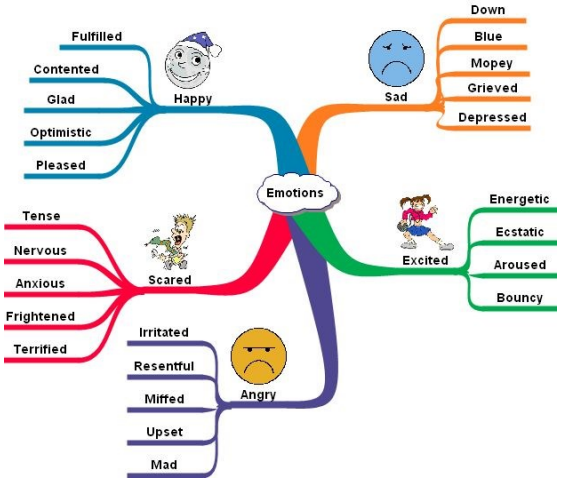

How many different emotions can you think of ? Make a spider diagram or list of all of your ideas. Try and use our exciting vocabulary. Not just sad and happy …

Task

On the next page you will see images from the story Supertato. How do you think the characters in the illustrations feel? Why do they feel like that?

Reception: Please write the number, draw the emotion on a face and write the emotion (e.g. happy, upset).

Year 1: Please write the number and a sentence explaining how the characters feel and why. " I think the carrot is scared because he thinks the Evil Pea is going to come back and hurt him."

English To identify and describe characters feelings.

1)

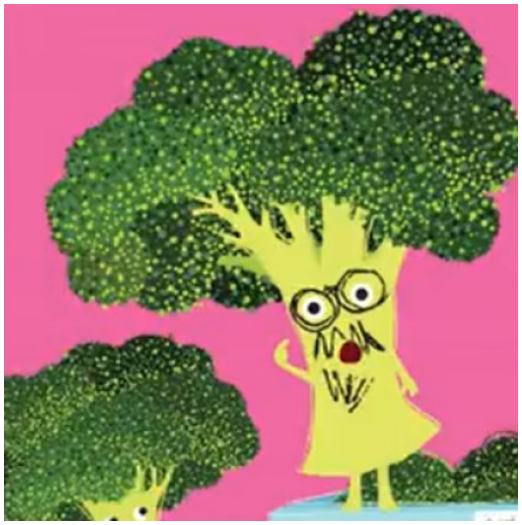

Broccoli

2)

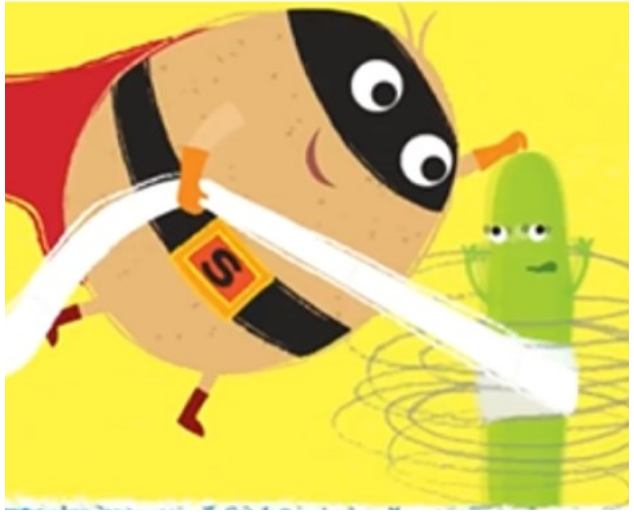

Cucumber

3)

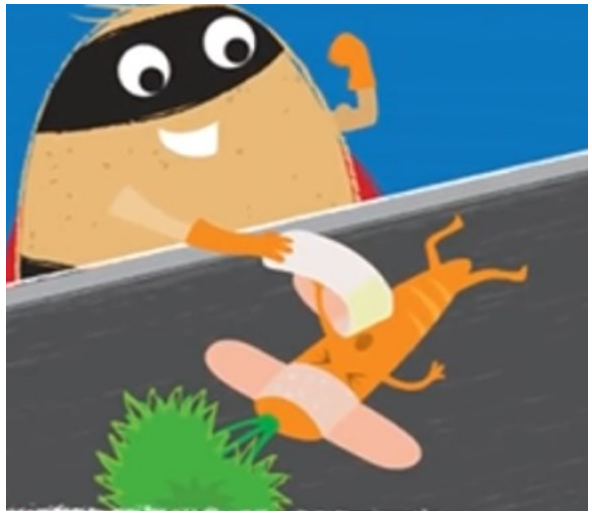

Carrot

4)

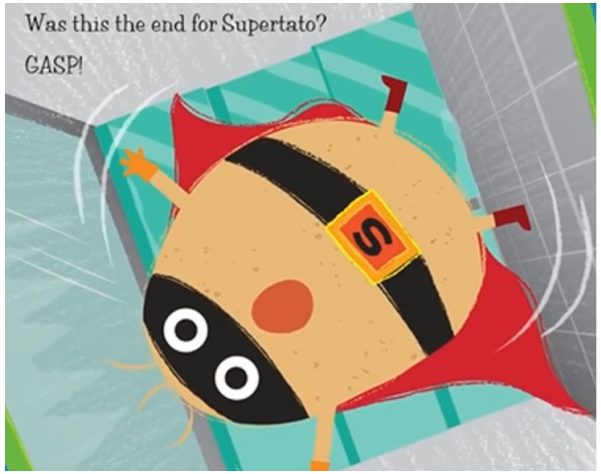

Supertato

5)

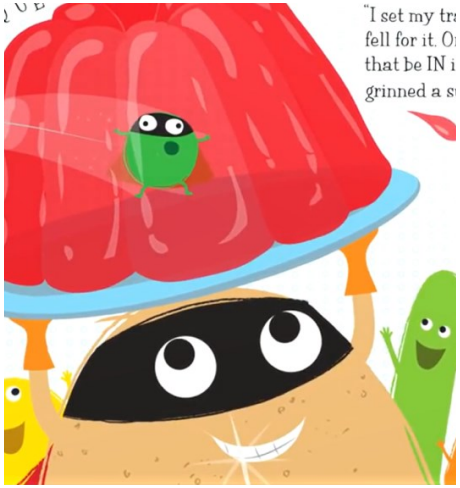

Supertato & Pea

Year 1, remember to use all of your year 1 skills from the checklist.

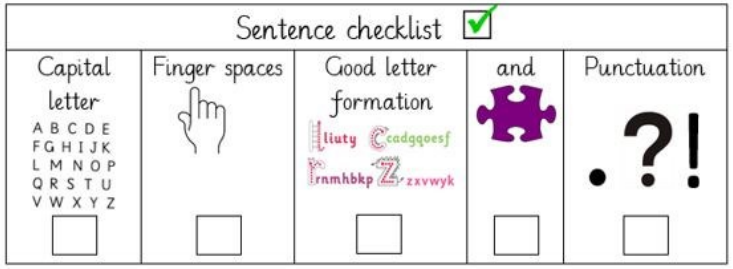

Maths LO: To identify properties of 2d shapes.

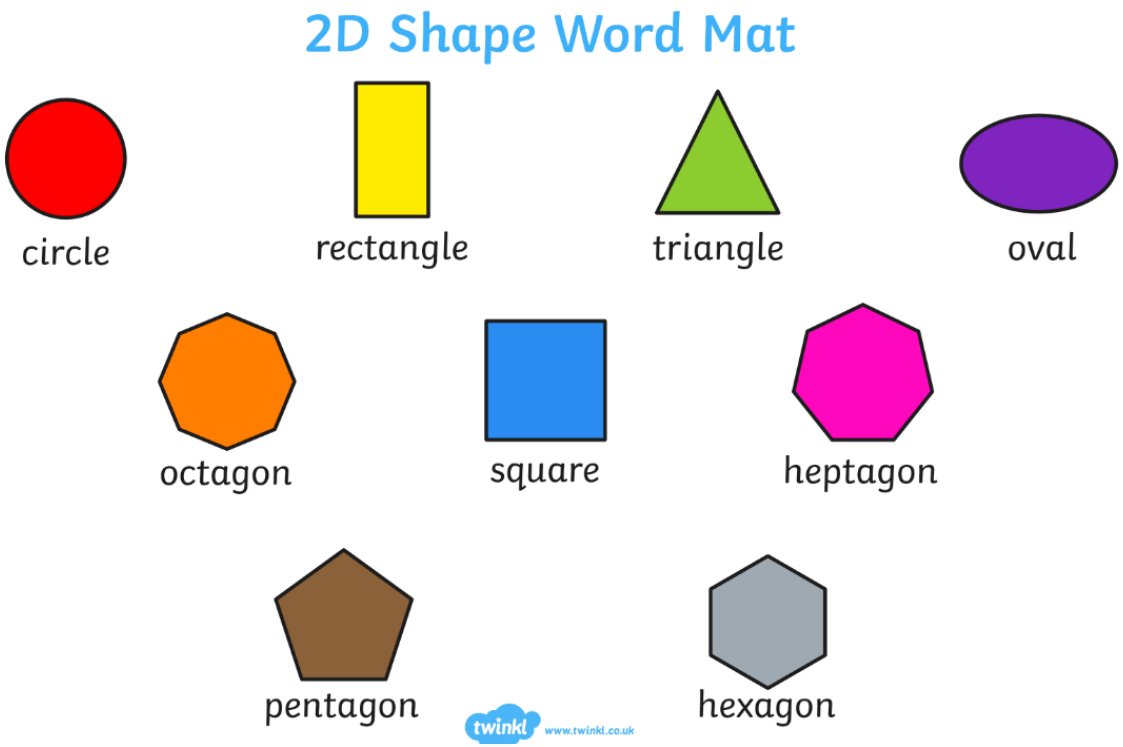

We have looked at a number of 2D shapes and their properties.

We have looked at straight sides, curved sides and vertices (corners).

Remember a curved side is like a circle and a straight side can be vertical, horizontal or diagonal.

Reception Maths: To identify properties of 2D shapes.

Task:

1)

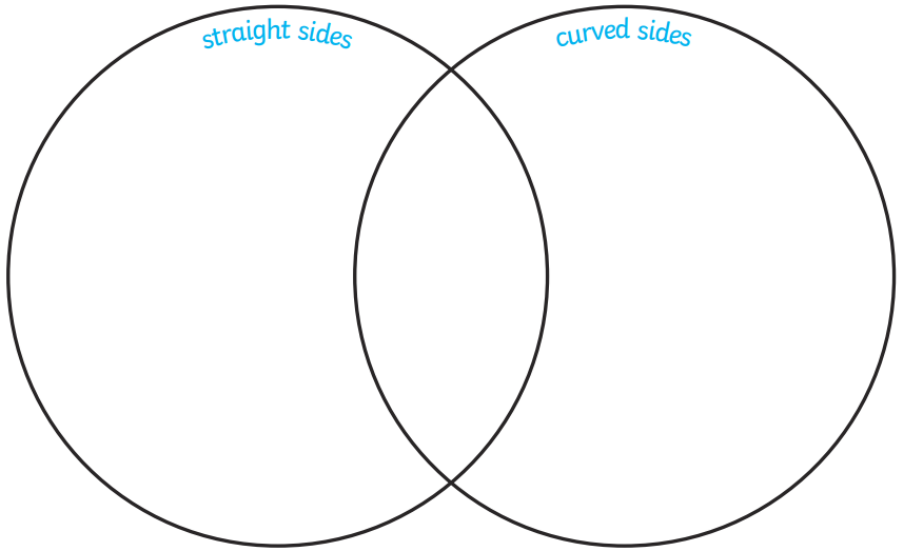

2)

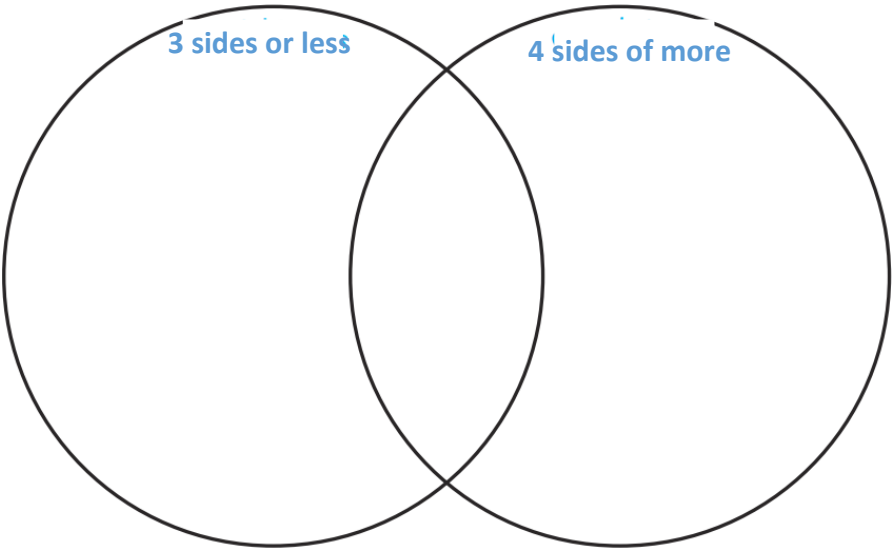

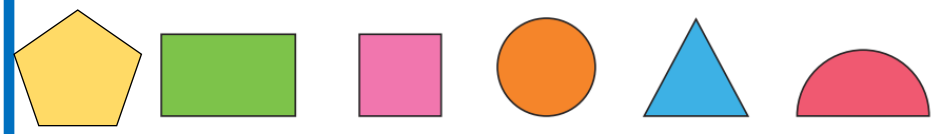

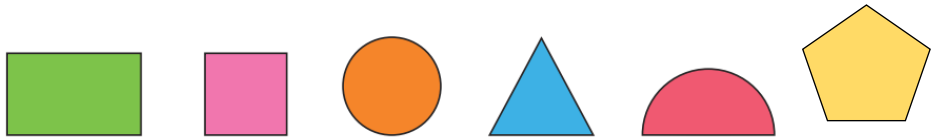

Place the shapes into the correct side of the Venn diagram. If your shape has both of the properties then you place it in the middle (the smallest section) of the Venn diagram. If you do not have a printer you can write the two headings down and cut these shapes out onto plain paper.

Year 1 Maths: To identify properties of 2D shapes.

Task:
Complete the properties for each shape in the table below.

2D Shape	Total Number of Sides	Number of Straight Sides	Number of Curved Sides	Number of Vertices	Name of Each Shape
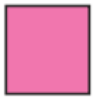					
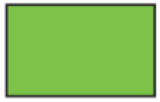					
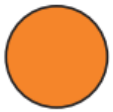					
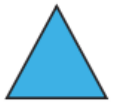					
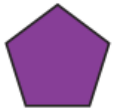					
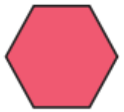					

Year 1 Maths :

Next complete the two questions below. You will find the answers on the next page

1)

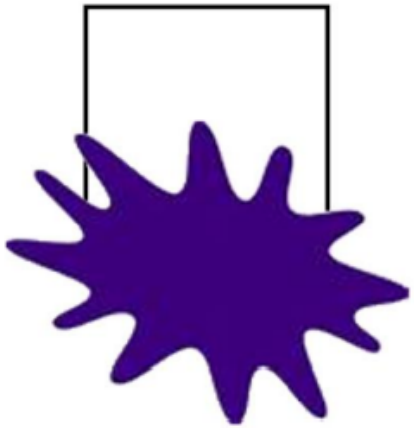

Part of a shape is hidden.

What shape could it be?

Is there more than one possibility?

Explain your thinking.

2)

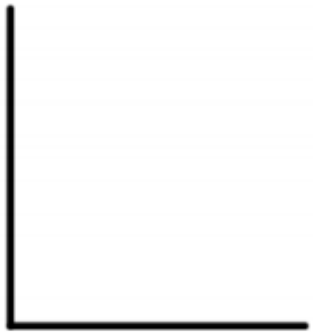

Here is part of a shape.

How many different ways can you complete the shape using one or more straight lines?

Compare your shape with a partner.

What is the same and what is different?

Year 1 Maths Answers

2D Shape	Total Number of Sides	Number of Straight Sides	Number of Curved Sides	Number of Vertices	Name of Each Shape
	4	4	0	4	square
	4	4	0	4	oblong
	1	0	1	0	circle
	3	3	0	3	triangle.
	5	5	0	5	pentagon
	6	6	0	6	hexagon

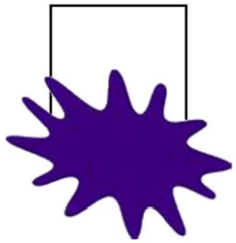

Part of a shape is hidden.

What shape could it be?

Is there more than one possibility?

Explain your thinking.

It could be a square because it can have 4 sides the same length.

IT could be a rectangle because it could have 2 longer sides and 2 short sides,

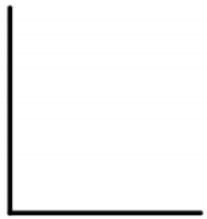

Here is part of a shape.

How many different ways can you complete the shape using one or more straight lines?

Compare your shape with a partner.

What is the same and what is different?

There are 3 ways to complete this shape using straight lines. Children can made a rectangle, square or triangle.

Maths (Extra activities)

You can keep practicing your maths skills by;

- number songs with Jack Hartmann on You tube
- Playing maths games on Top Marks
- Playing maths games on education.com
- Making numerals out of household objects/ Lego
- Playing dominos
- Playing board games
- Playing cards

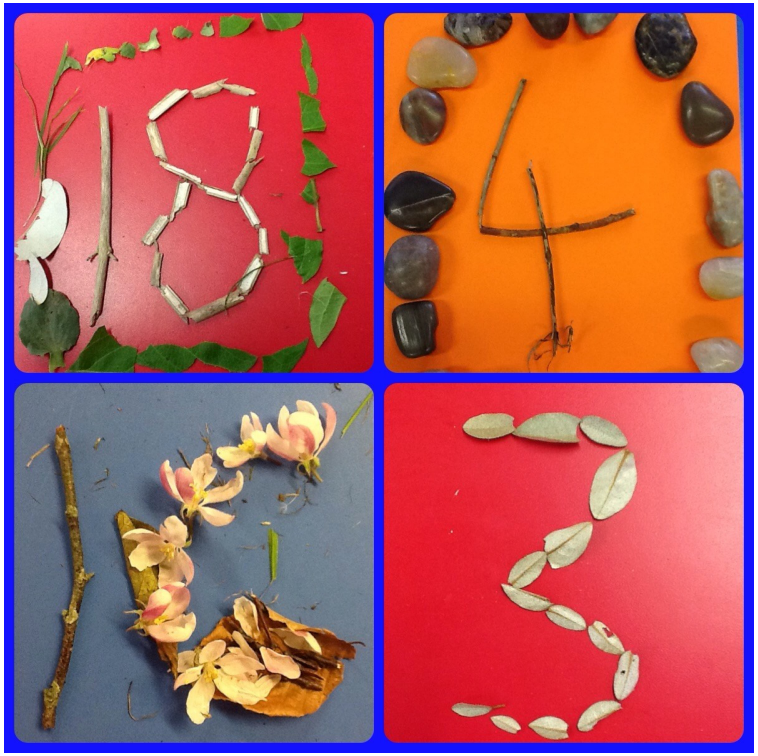

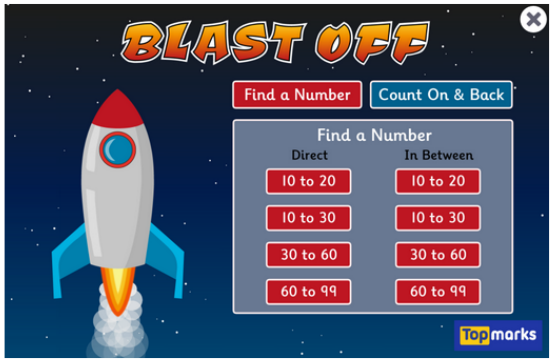

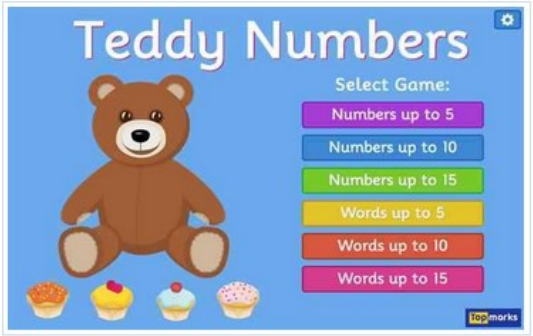

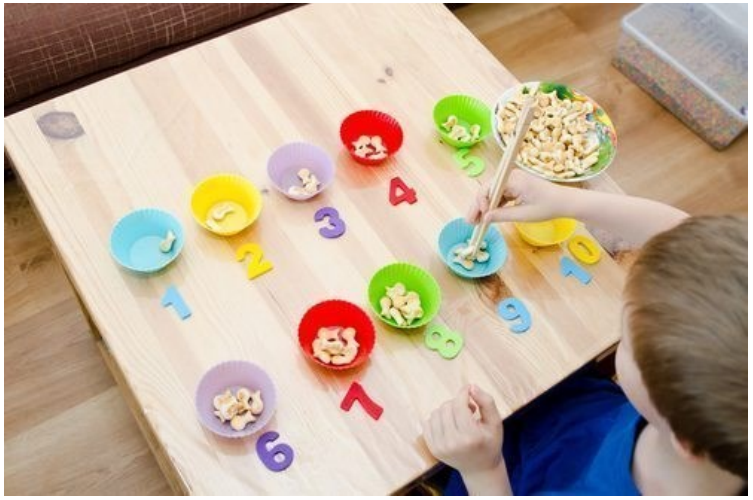

Computing : To identify keys on a keyboard.

In computing last week we began finding keys on a keyboard by playing games. Our aim is to be able to write our first or full name with capital letters (year 1) by the end of this half term.

To start play 'find it…'

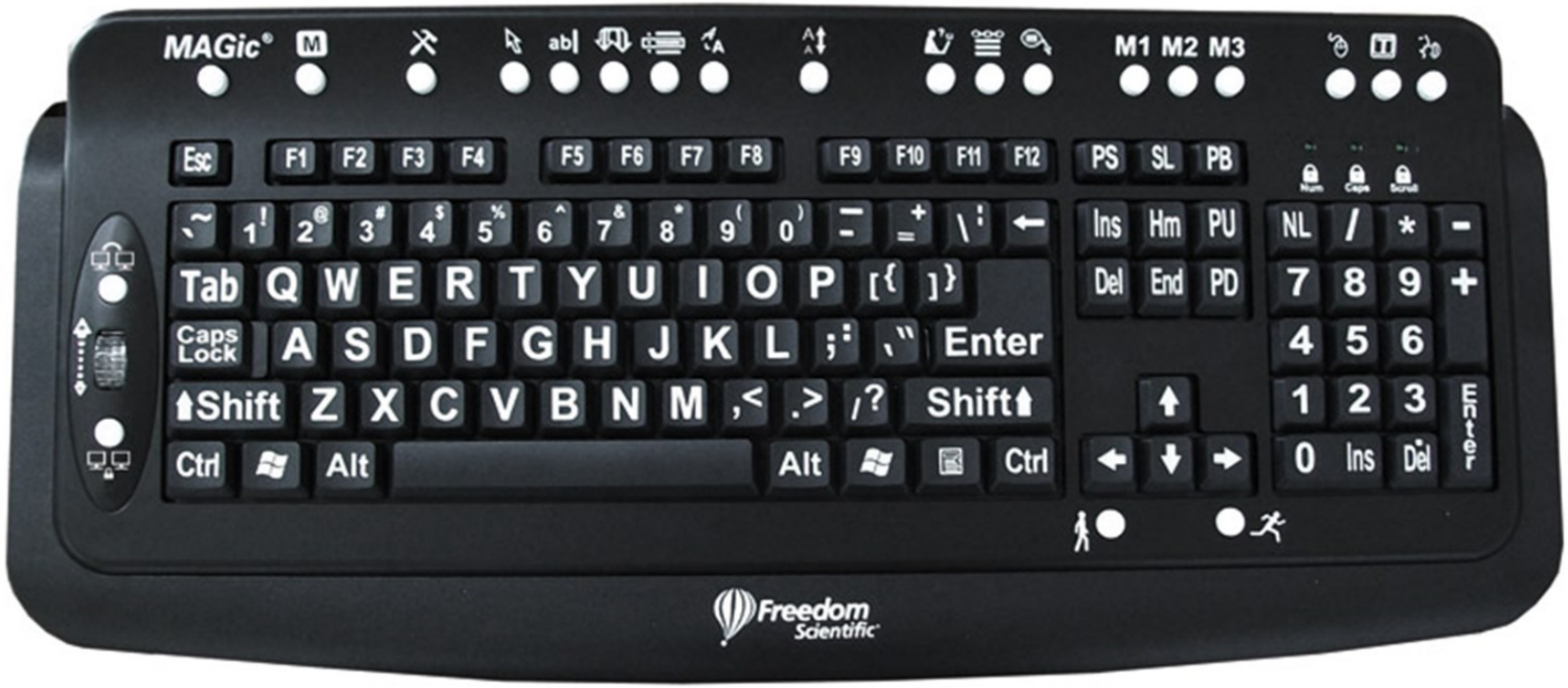

Parents or an adult will say "Find me ….E", using the key board below find the letter.

Then you can choose from a game on the following page.

Computing: Typing Skills

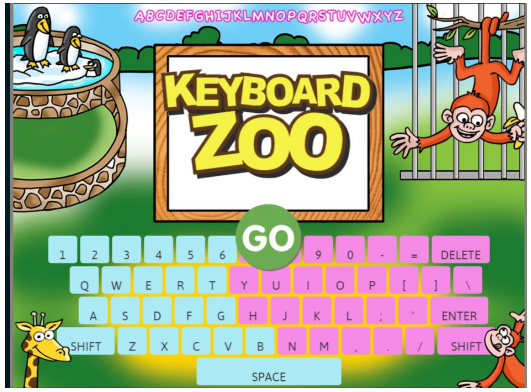

Warm up your fingers by playing 'Keyboard Zoo'

https://www.abcya.com/games/cup_stack_typing_game

If you do not have a laptop, please practice finding the letters of your name, using the keyboard on the previous page.

Following this you could practice writing your name in our pre-cursive handwriting which has been modelled for you at the front of your remote learning book.

Next you can choose between

'Cup stacking' or 'JR Typing Rocket'

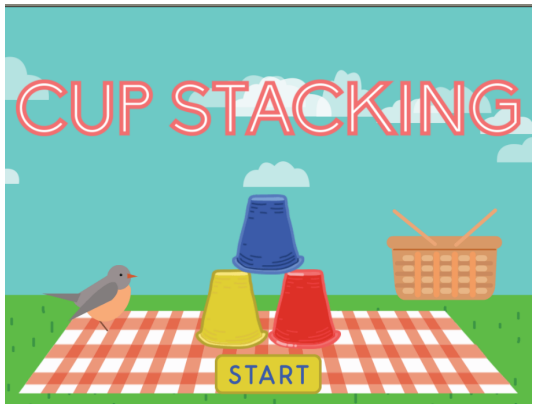

https://www.abcya.com/games/cup_stack_typing_game

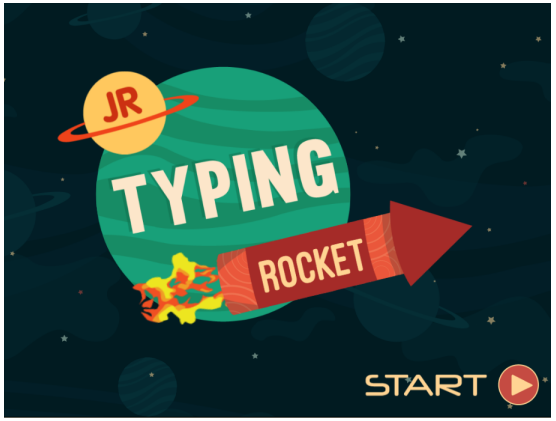

https://www.abcya.com/games/typing_rocket

Reading time

This week we are going to continue developing our **inference** skills. Inference means we use clues from the pictures and text to work out an answer.

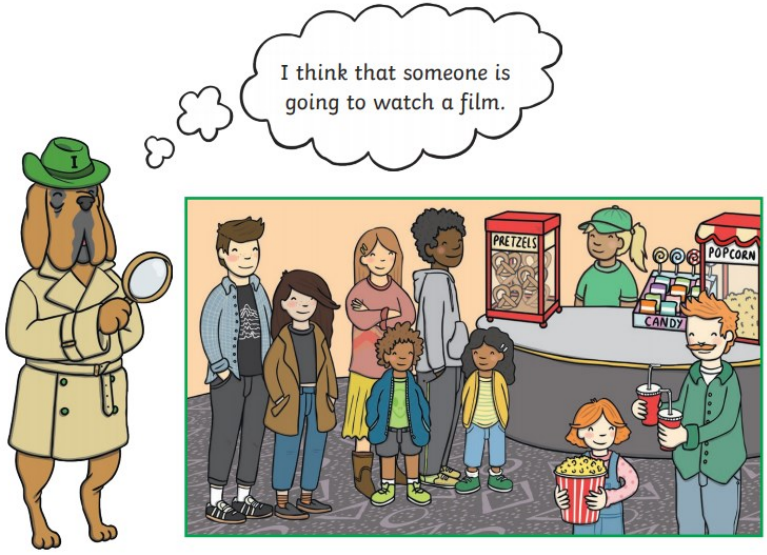

Can you spot the same clues as Iggy?

Circle what makes him think that.

Explain what makes him think that.

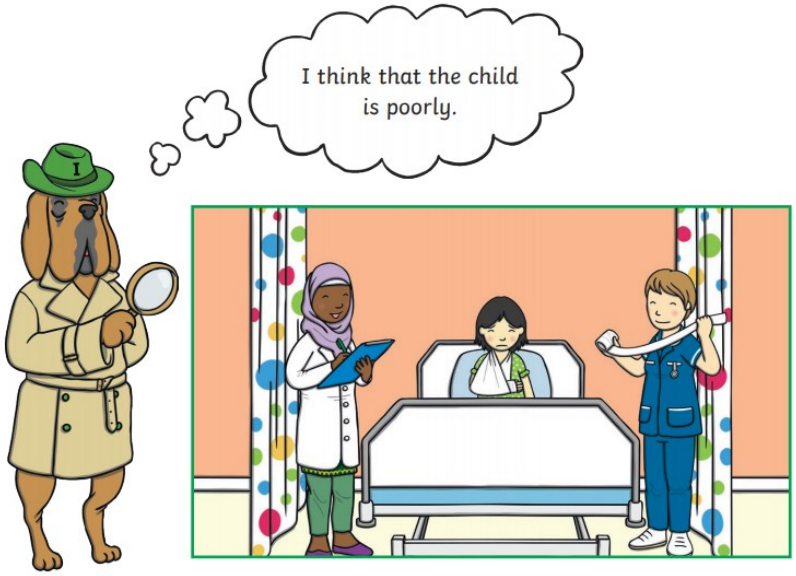

Can you spot the same clues as Iggy?

Circle what makes him think that.

Explain what makes him think that.

Reception, your adults can write your answers for you. But, **you** need to do the thinking. Year 1 you can write your answers in your remote learning book. Adults use the sentence “tell me more.” to encourage children to add more detail to their answers.

Spellings

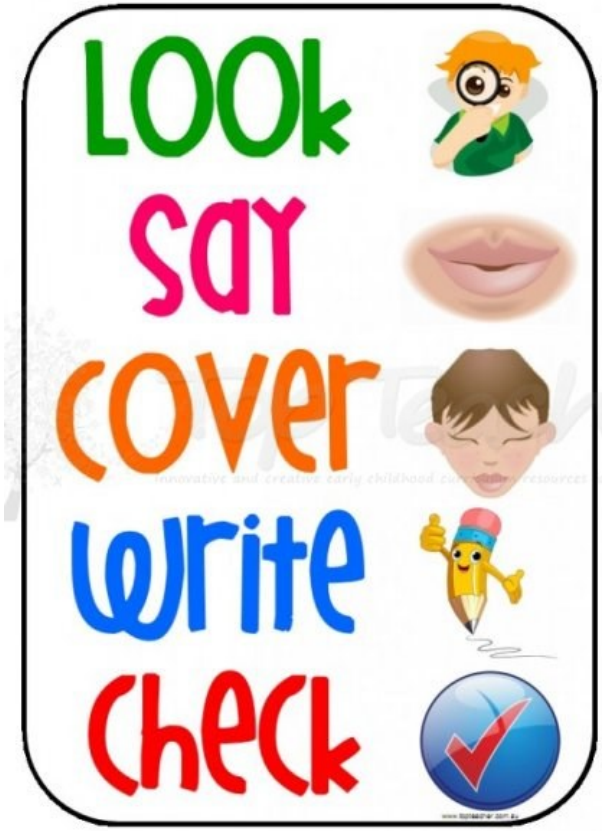

It's time to practice spelling our tricky words

Reception

1. he
2. me
3. into
4. she
5. my

Year 1

1. one
2. little
3. when
4. out
5. there

Reception, practice these tricky words again. Tomorrow we will practice writing green words.

Year 1, can you write these words in a sentence?

"one little frog on a log.

P.E

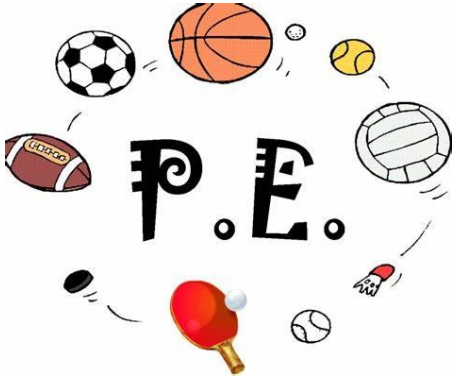

Visit our ‘PE at Home’ page for your P.E challenge with Mr Ashworth

https://www.st-philips.lancs.sch.uk/page/pe-at-home/89749

Or try click on the images below for an alternative

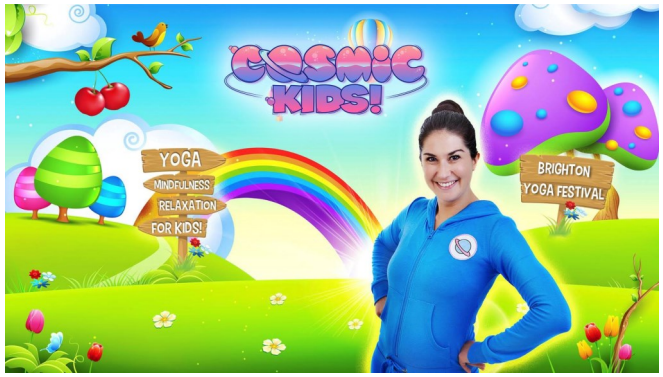

https://www.youtube.com/user/CosmicKidsYoga

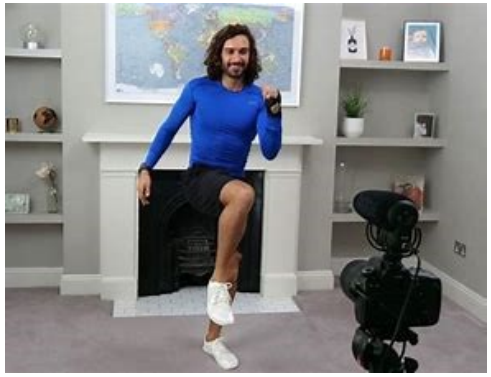

https://www.youtube.com/user/thebodycoach1

PPP HOME PE

STAY ACTIVE AND KEEP FIT WHILE AT HOME

https://primarypeplanning.com/home-pe

Worship

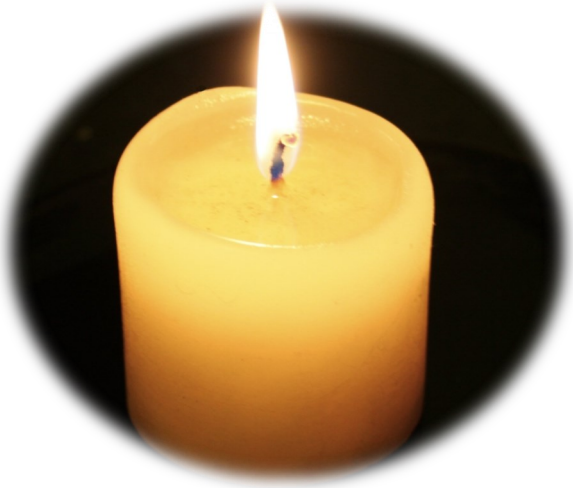

Visit our 'Worship at Home' page for our daily worship

https://www.st-philips.lancs.sch.uk/page/worship-at-home/89768